POUR L'ÉCOLE
DE LA CONFIANCE

# REPÈRES
# CE1 2020

**Prénom de l'élève**

**Nom de l'élève**

**Classe de l'élève**

MINISTÈRE
DE L'ÉDUCATION
NATIONALE
ET DE LA JEUNESSE
*Liberté*
*Égalité*
*Fraternité*

# SÉQUENCE 1

# FRANÇAIS

# Exercice 1

Pour préparer la tarte, déroulez la pâte au fond du moule puis ajoutez de la compote par-dessus. Etalez celle-ci avec le dos d'une cuillère. Disposez ensuite les pommes sur cette préparation. Enfournez et laissez cuire pendant 25 minutes.

**1- Ce texte est :**

| | | | |
|---|---|---|---|
| un documentaire. | une recette. | un menu. | un album. |

**2- Ce texte permet de préparer :**

| | | | |
|---|---|---|---|
| une compote de pommes. | des crêpes. | une tarte aux pommes. | une tarte aux poires. |

**3- Que doit-on étaler ?**

| | | | |
|---|---|---|---|
| de la compote | des pommes | du sucre | des poires |

**4- Comment fait-on cuire le plat ?**

| | | | |
|---|---|---|---|
| dans une poêle | dans une casserole | dans un four | au barbecue |

# Exercice 2

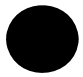

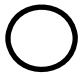

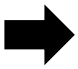

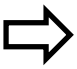

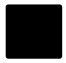

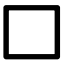

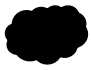

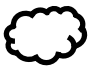

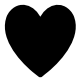

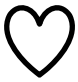

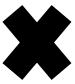

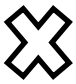

## Exercice 3

La moto suit le vélo.

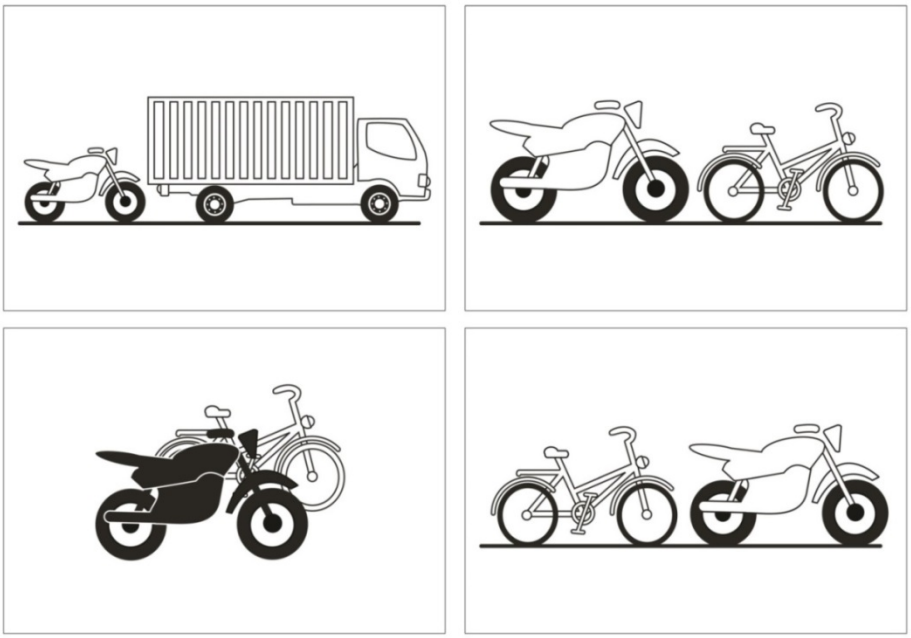

La fille ne court pas.

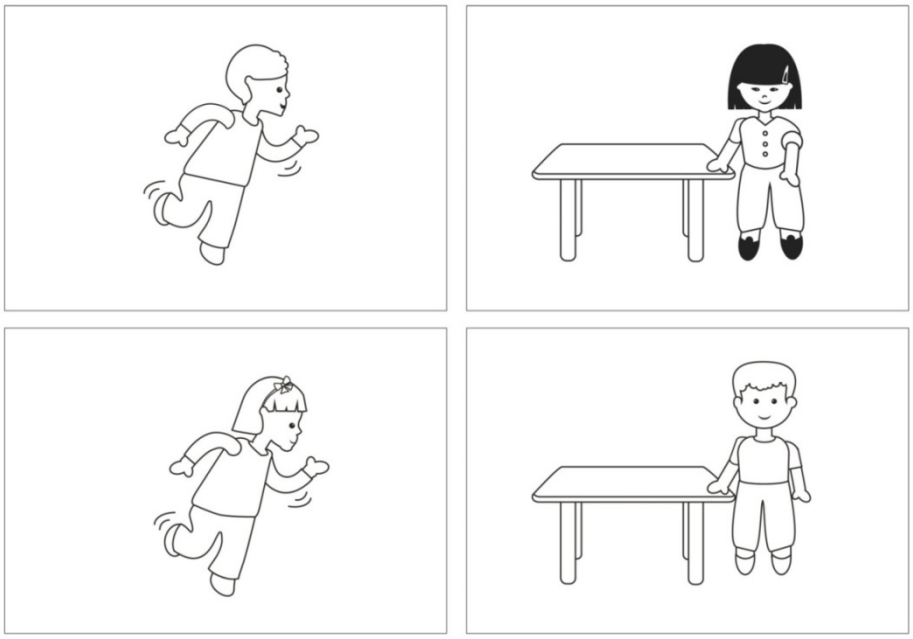

## Exercice 3 (suite)

Le chat est petit mais pas noir.

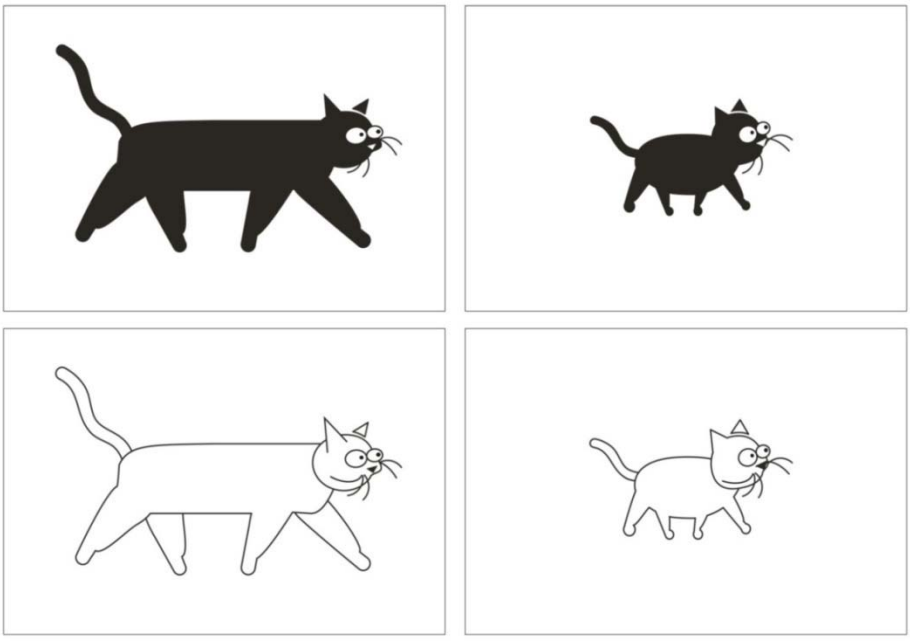

La dame le porte.

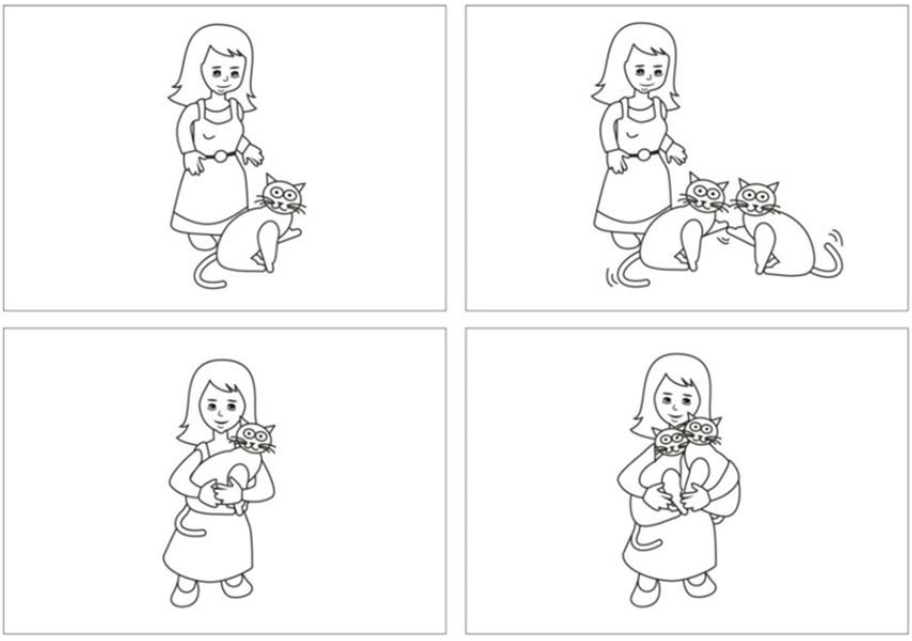

## Exercice 3 (suite)

Le chat est devant la niche.

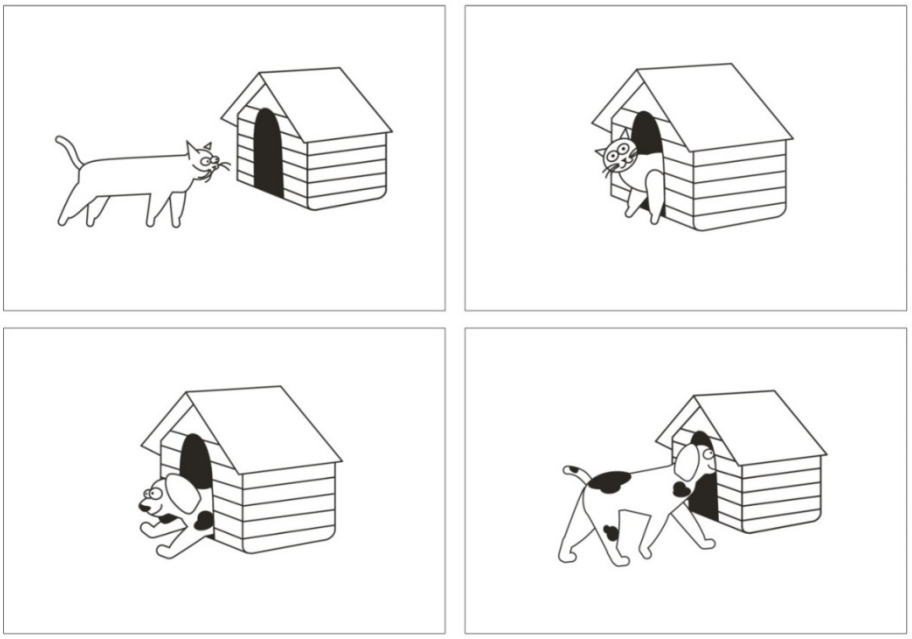

Le garçon les regarde.

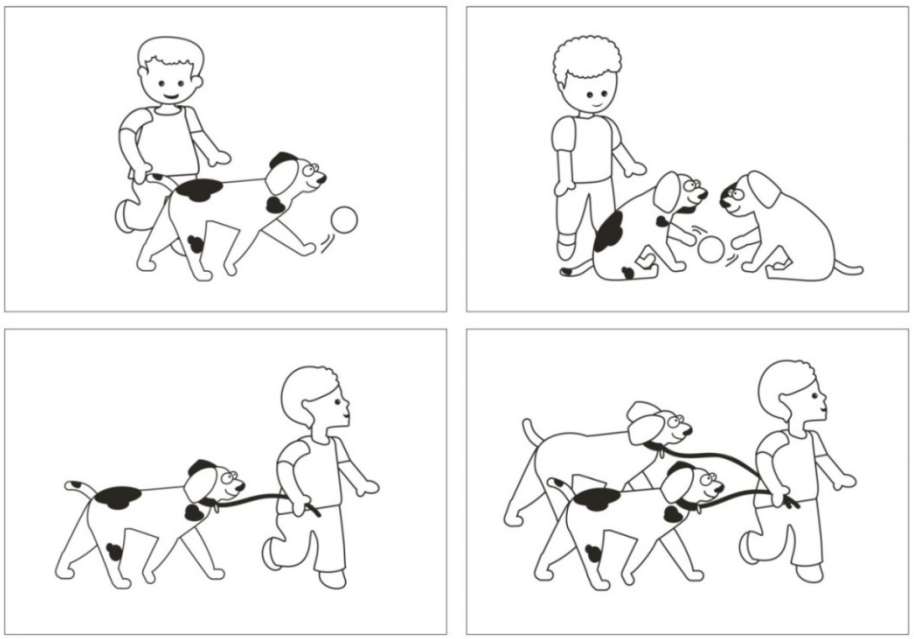

## Exercice 3 (suite)

Le garçon est poussé par la fille.

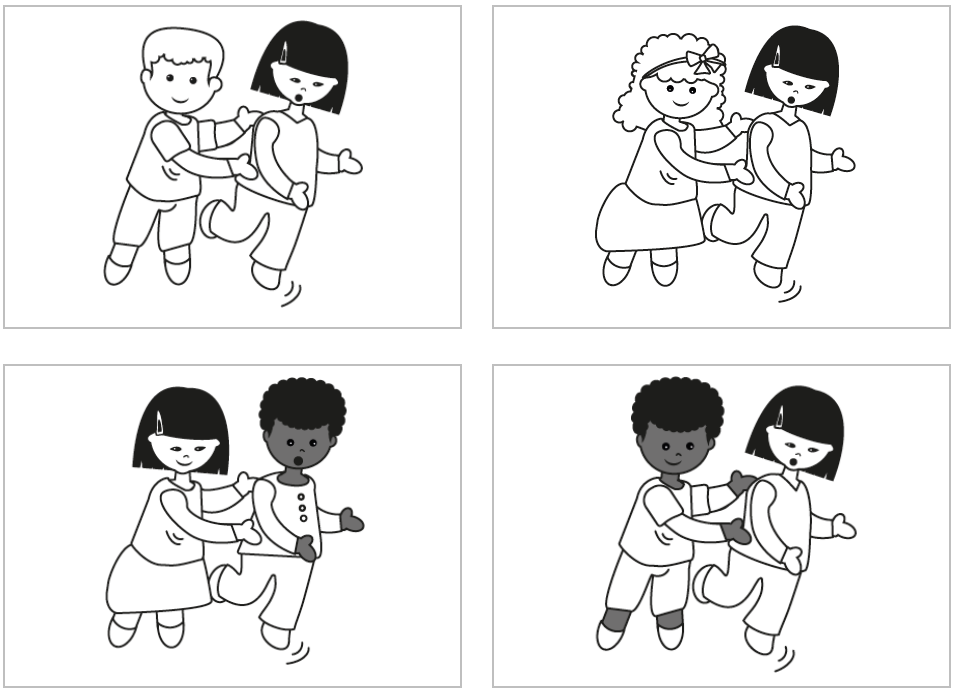

L'étoile est dans le cercle.

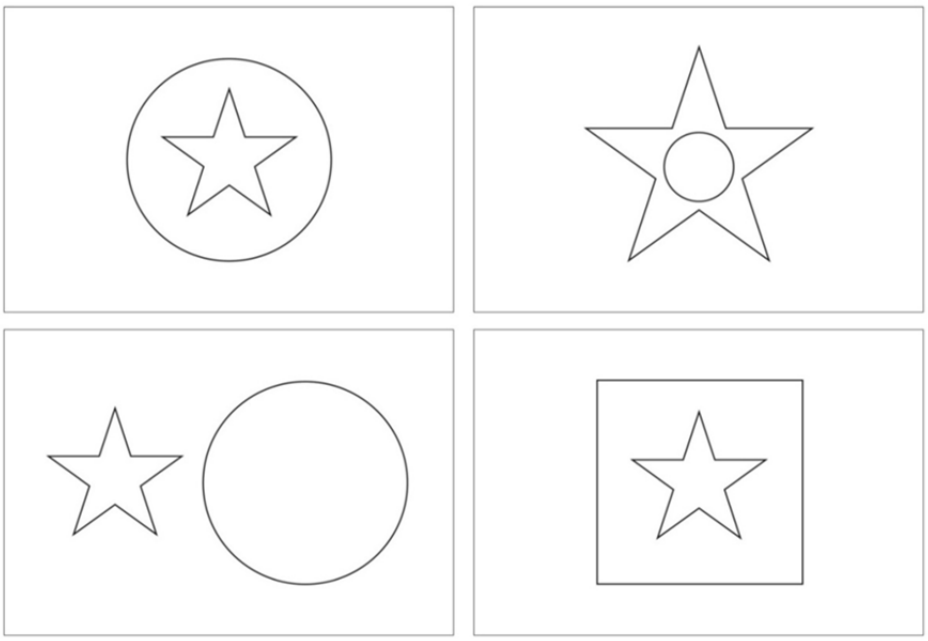

## Exercice 3 (suite)

Le vélo est suivi par la moto.

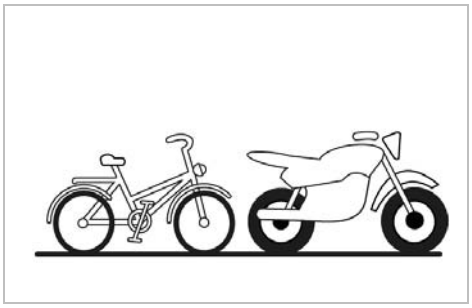

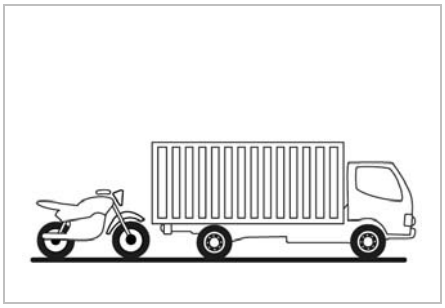

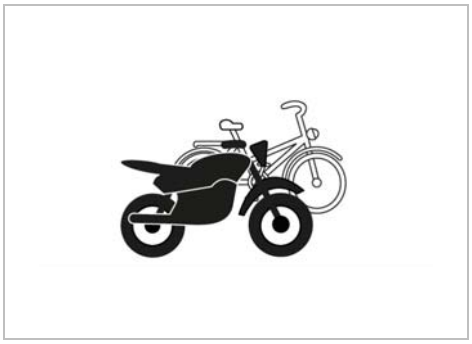

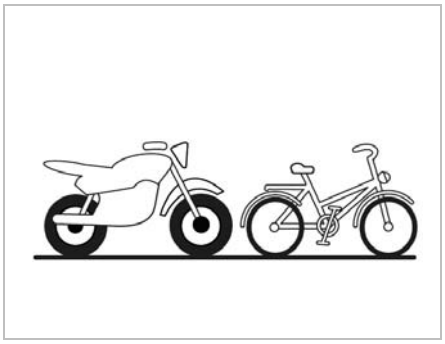

Le garçon qui part à l'école porte un bonnet.

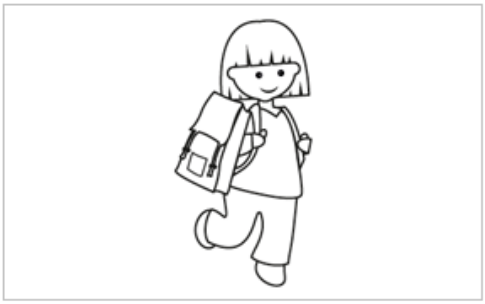

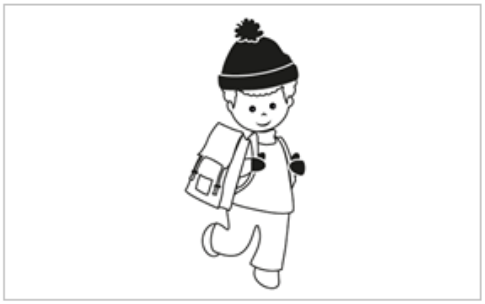

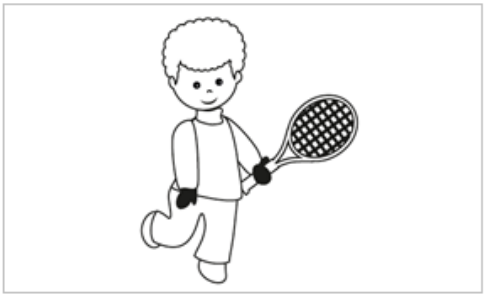

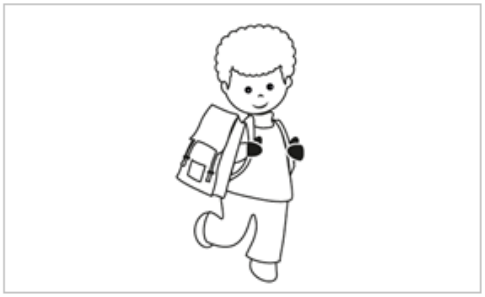

# Exercice 4

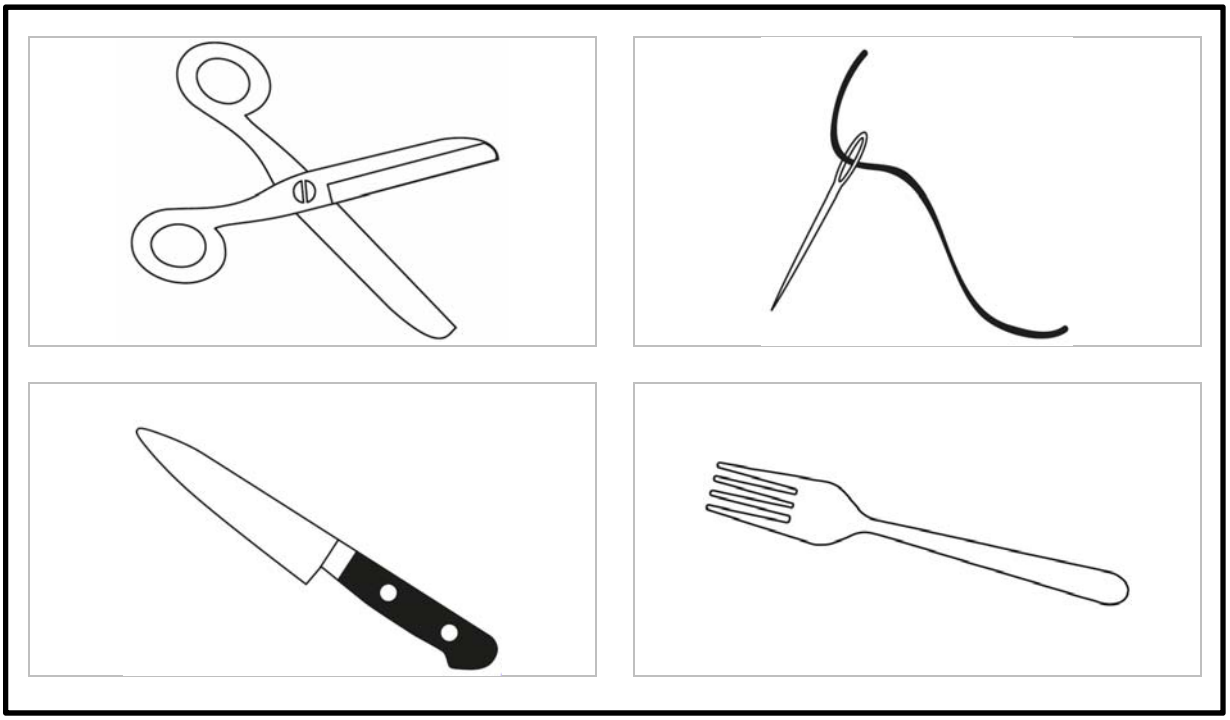

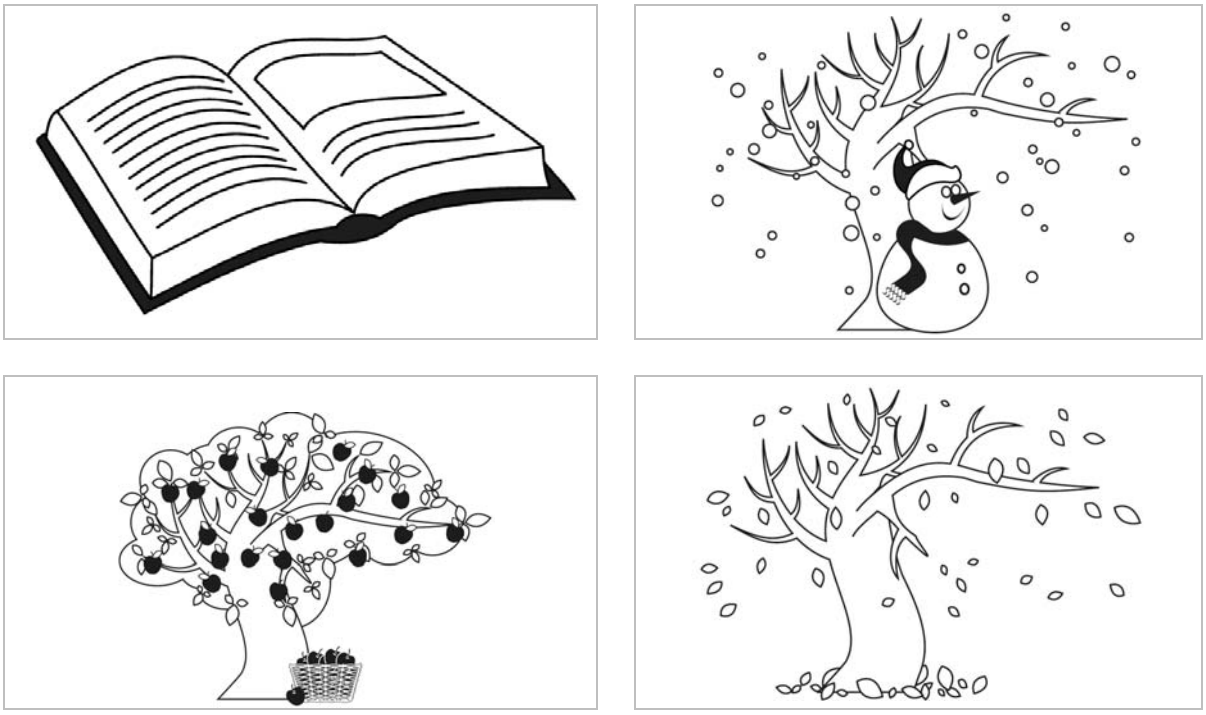

# Exercice 4 (suite)

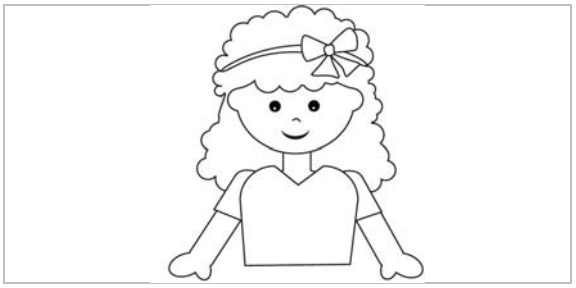

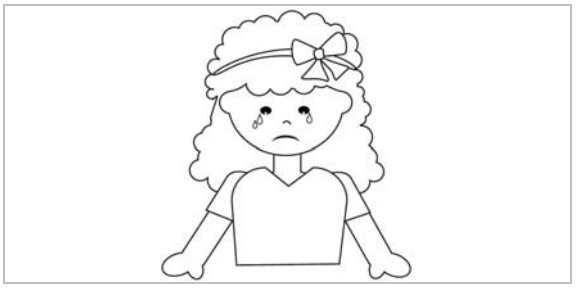

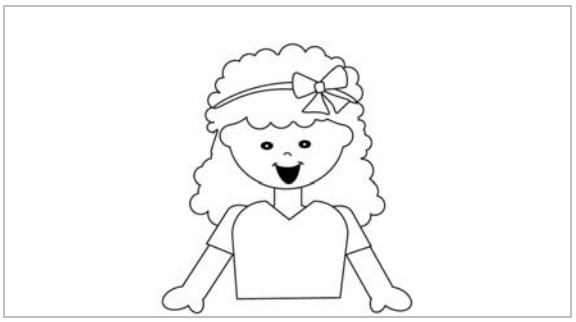

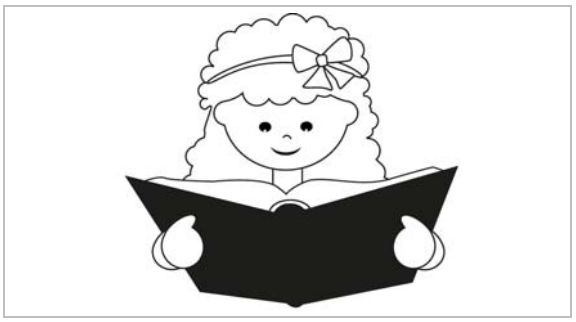

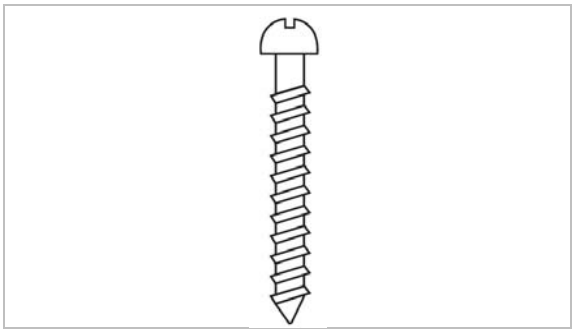

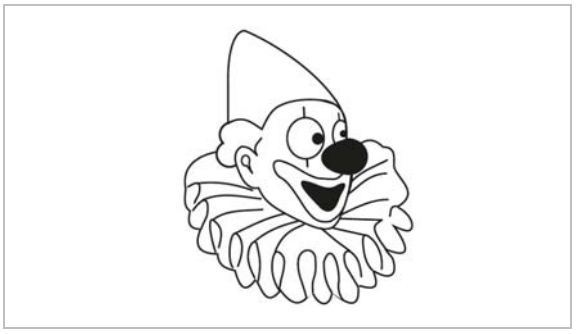

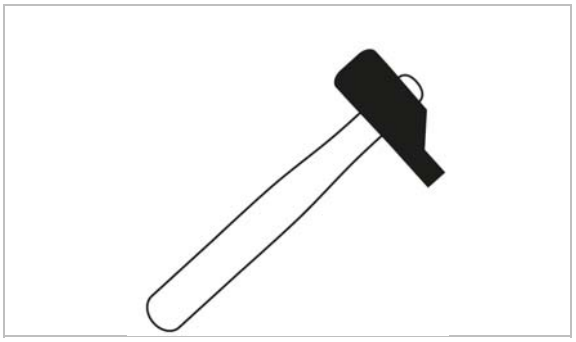

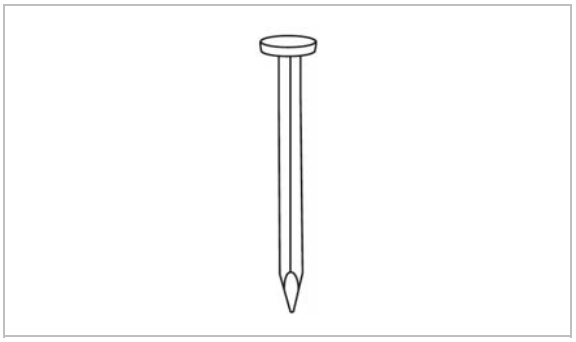

# Exercice 4 (suite)

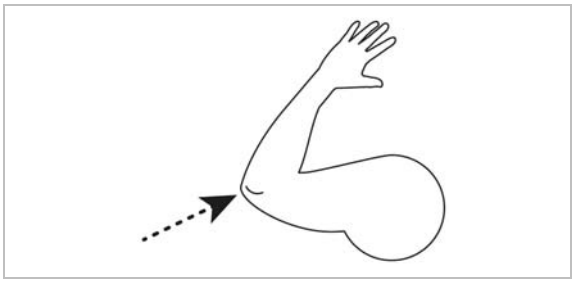

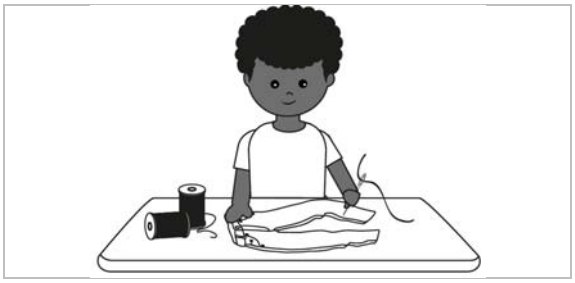

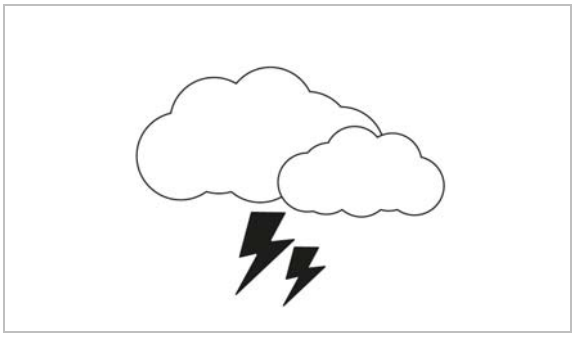

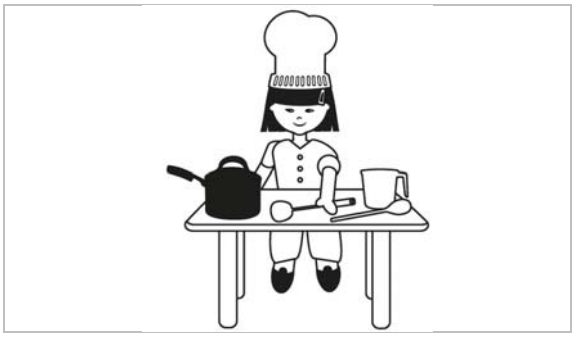

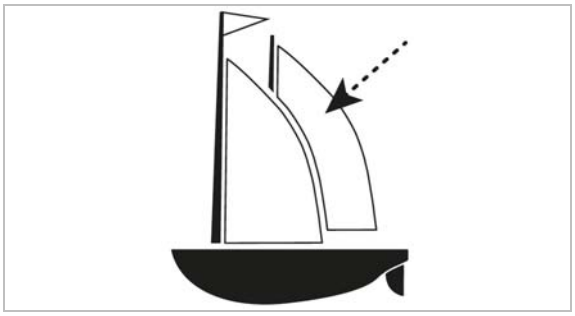

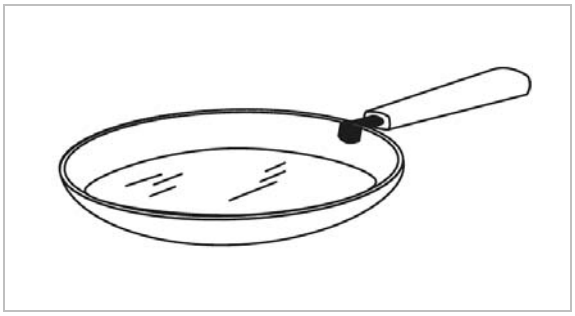

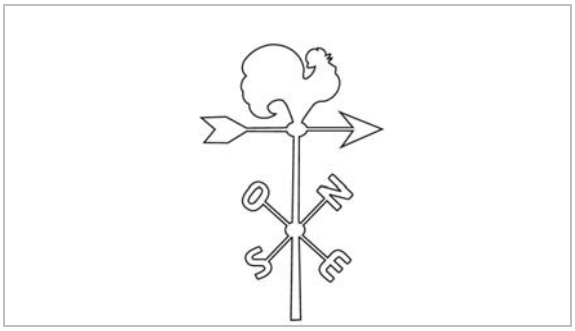


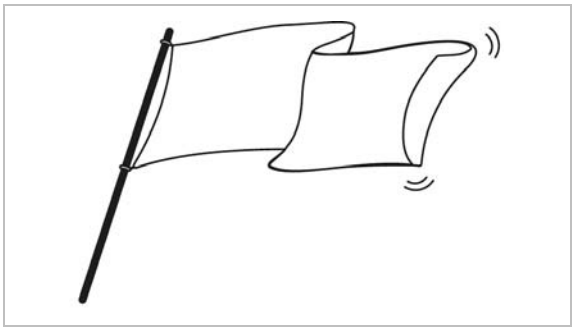

# Exercice 4 (suite)

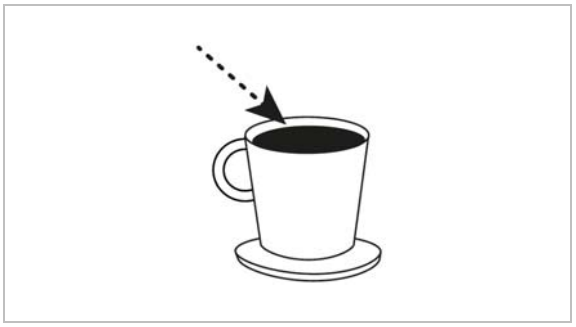

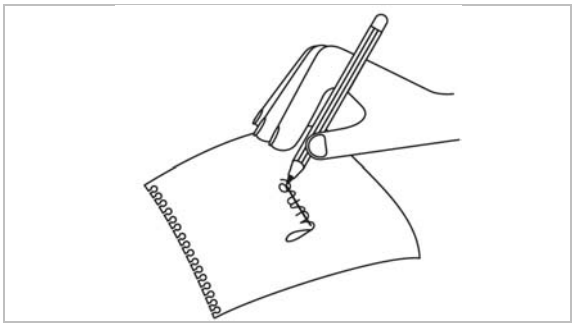

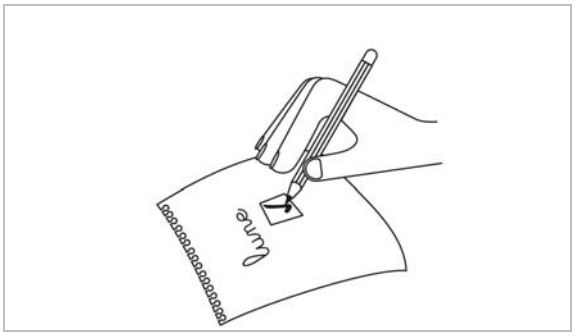

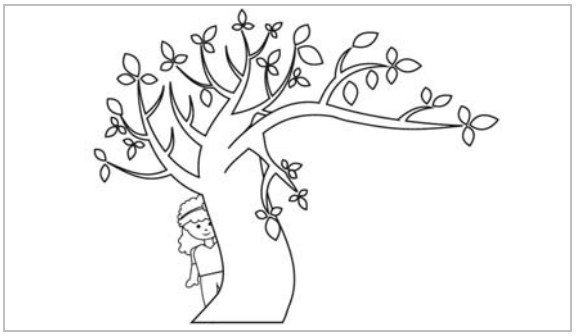

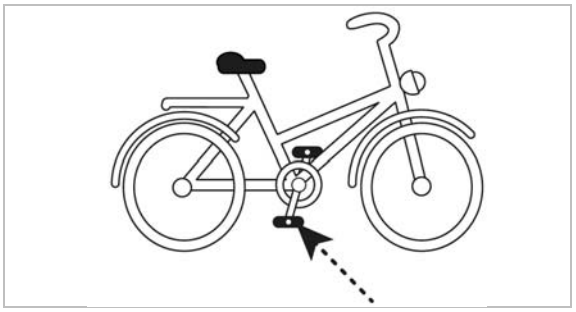

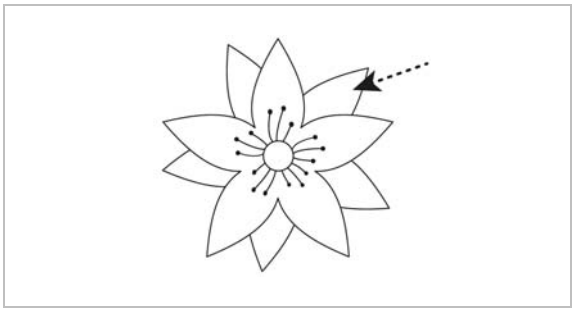

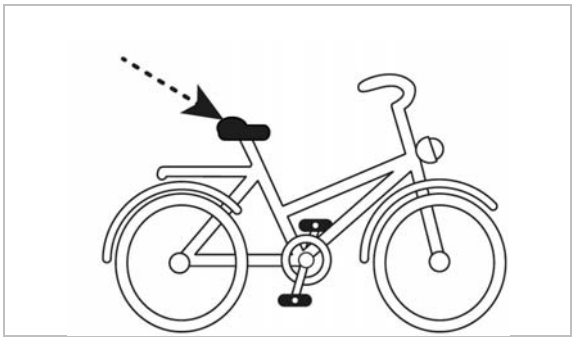

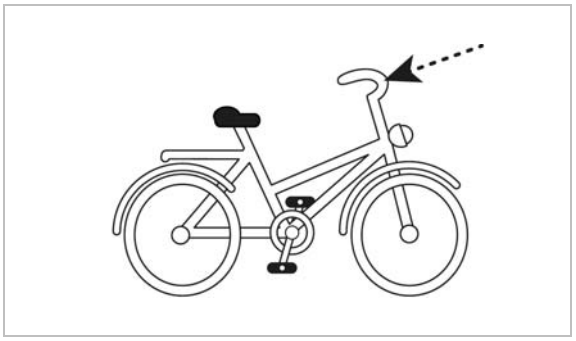

# Exercice 4 (suite)

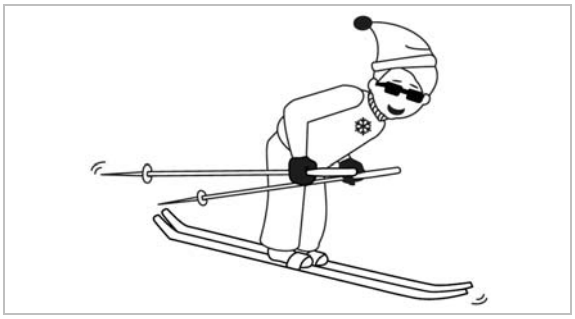

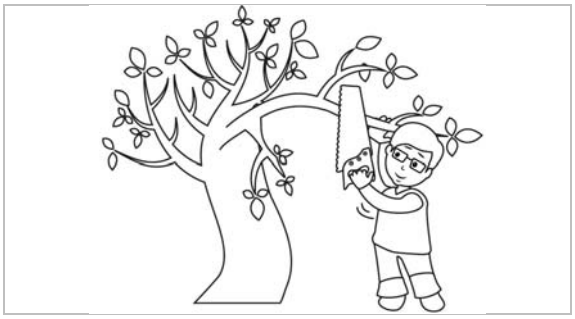

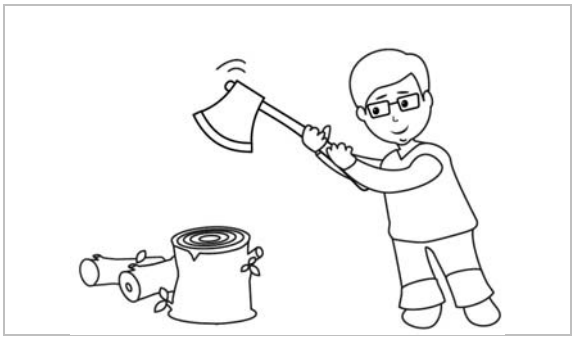

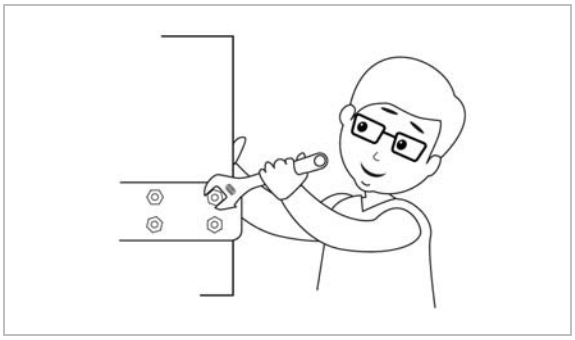

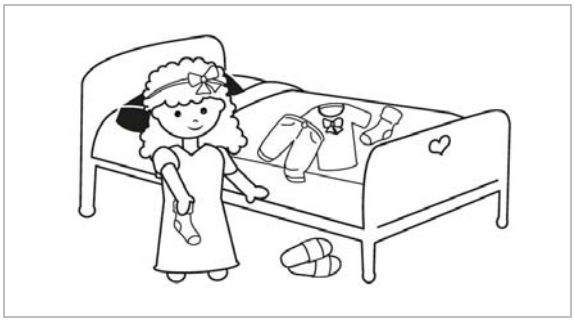

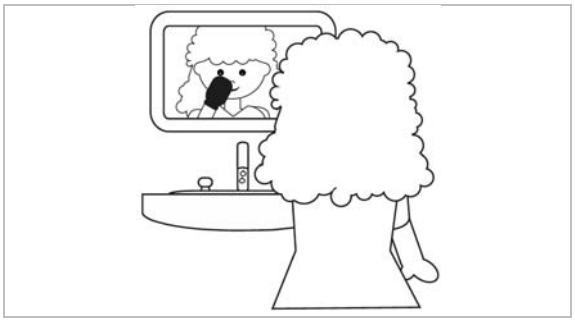

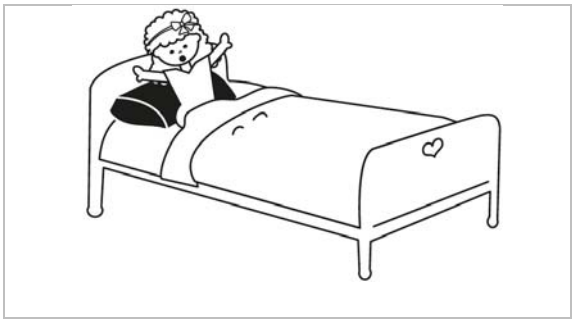

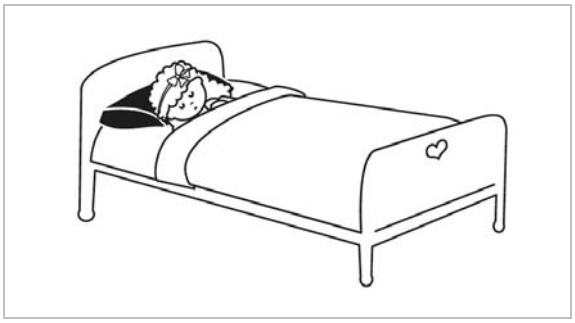

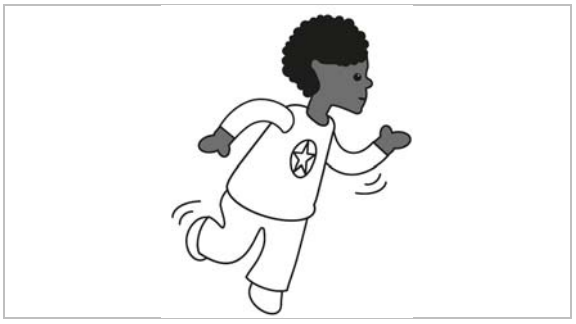

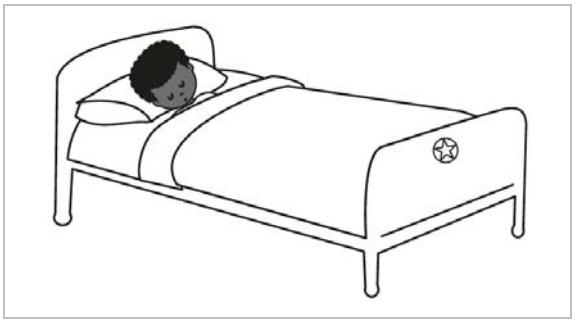

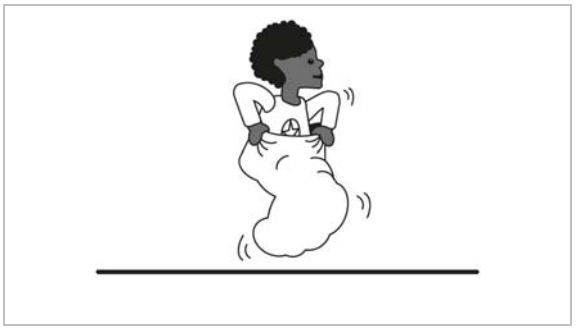

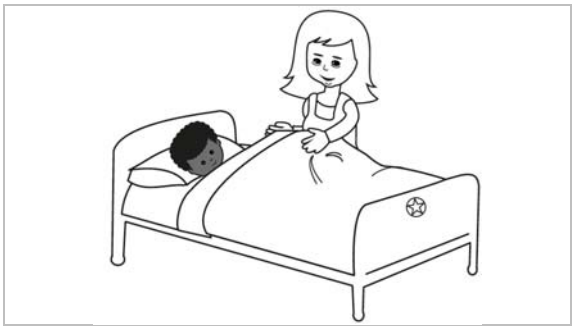

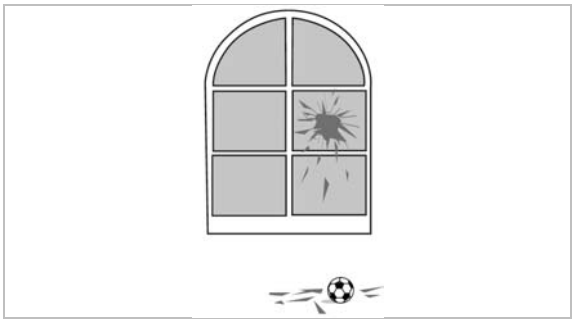

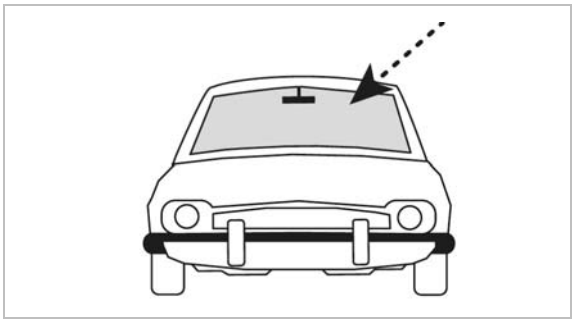

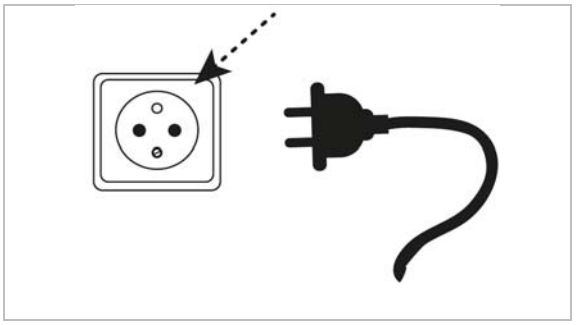

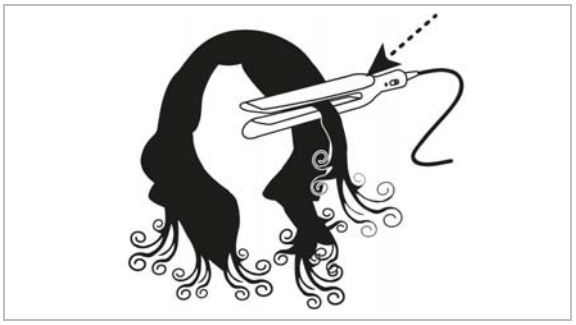

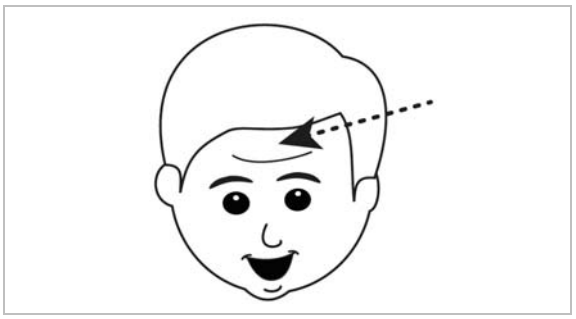

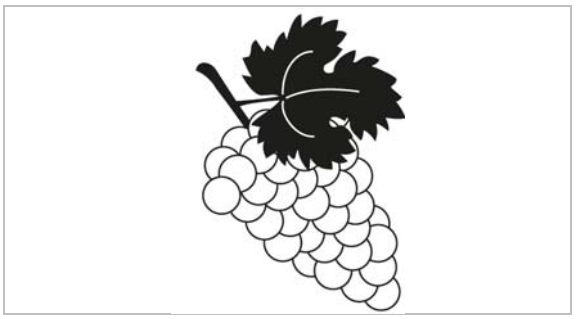

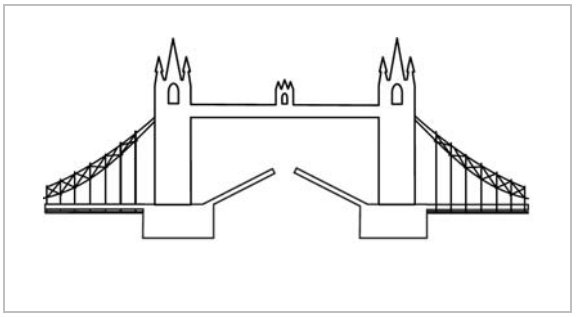

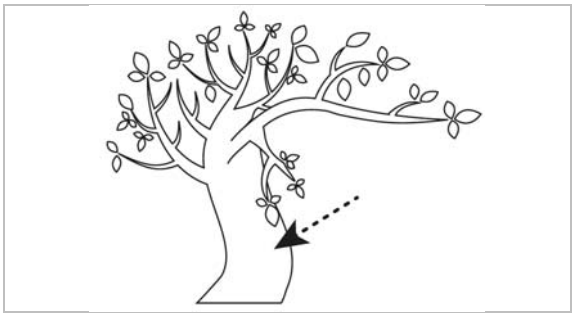

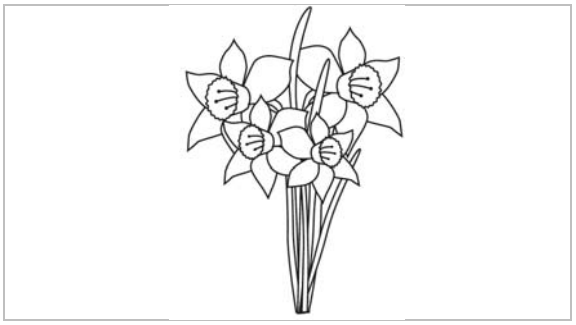

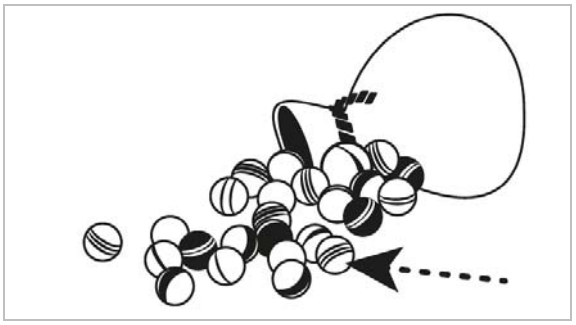

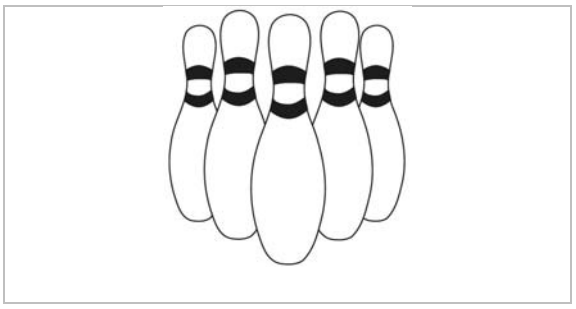

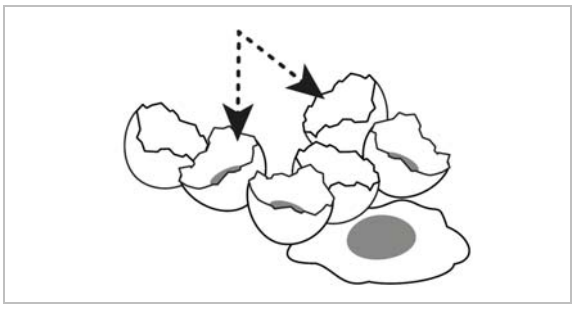

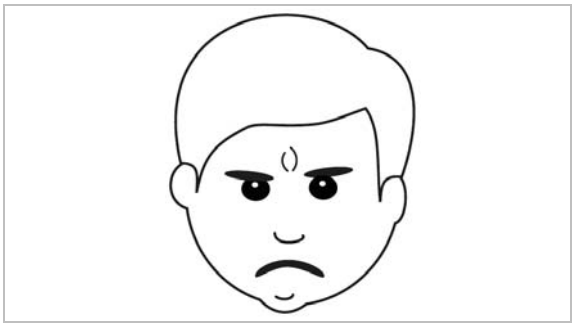

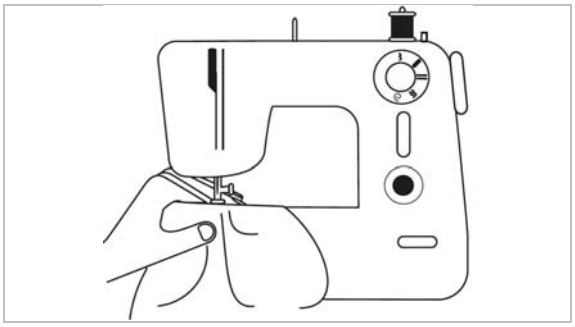

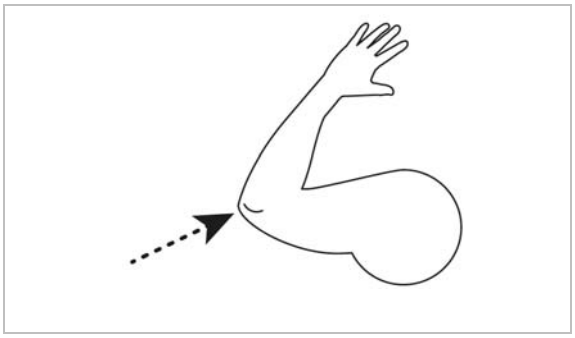

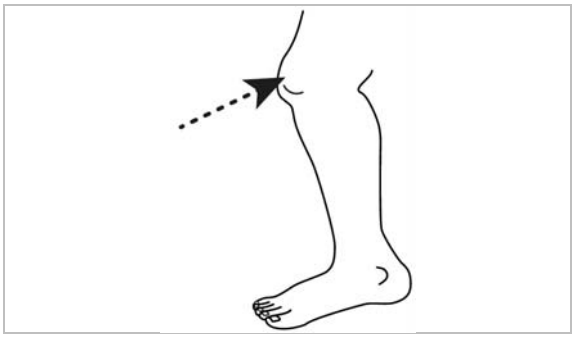

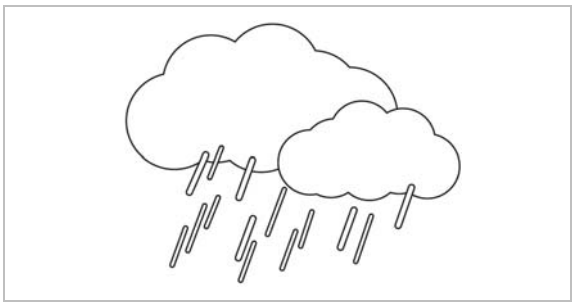

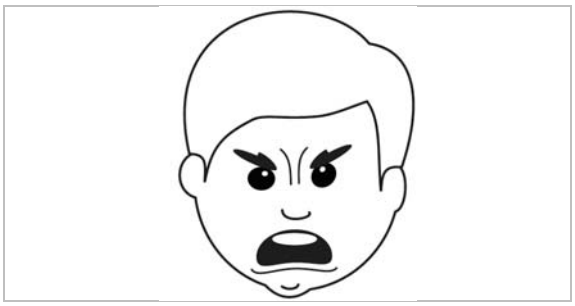

# Exercice 4 (suite)

# Exercice 4 (suite)

# Exercice 4 (suite)

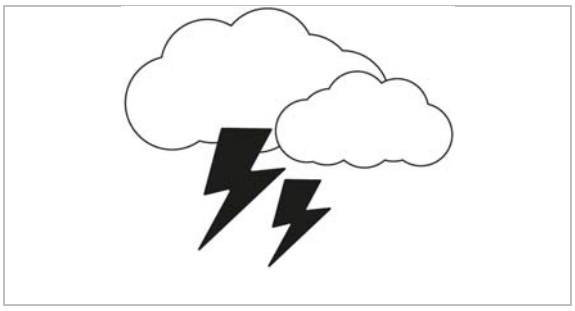

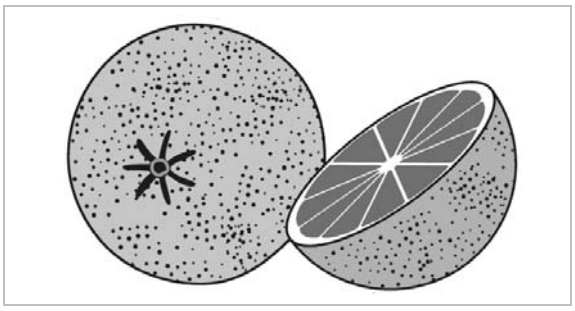

# SÉQUENCE 2

# MATHÉMATIQUES

## Exercice 5

| | | | | | |
|---|---|---|---|---|---|
| 2 | 10 | 7 | 1 | 9 | 6 |
| 92 | 89 | 29 | 30 | 20 | 9 |
| 67 | 7 | 60 | 77 | 70 | 57 |
| 4 | 20 | 70 | 80 | 90 | 10 |
| 60 | 46 | 54 | 64 | 74 | 4 |
| 16 | 76 | 60 | 66 | 86 | 70 |
| 5 | 54 | 64 | 44 | 50 | 45 |
| 29 | 68 | 78 | 89 | 88 | 98 |
| 63 | 38 | 37 | 70 | 73 | 83 |
| 80 | 38 | 73 | 13 | 83 | 93 |
| 80 | 90 | 9 | 19 | 89 | 99 |

## Exercice 6

14 10 13 6 15 4

27 28 21 7 14 29

## Exercice 6 (suite)

5 1 12 10 6 11

## Exercice 7

7

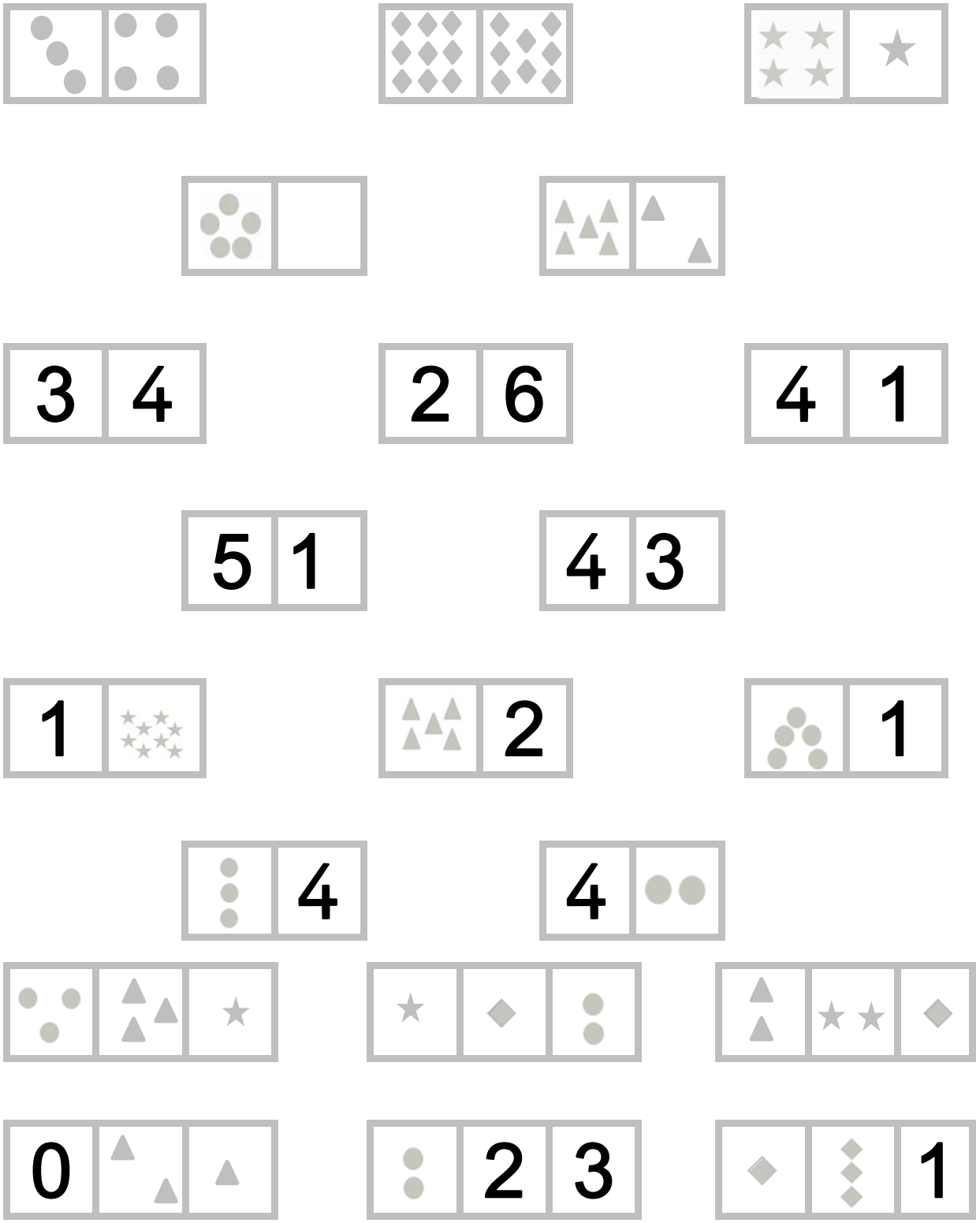

## Exercice 7 (suite)

# 13

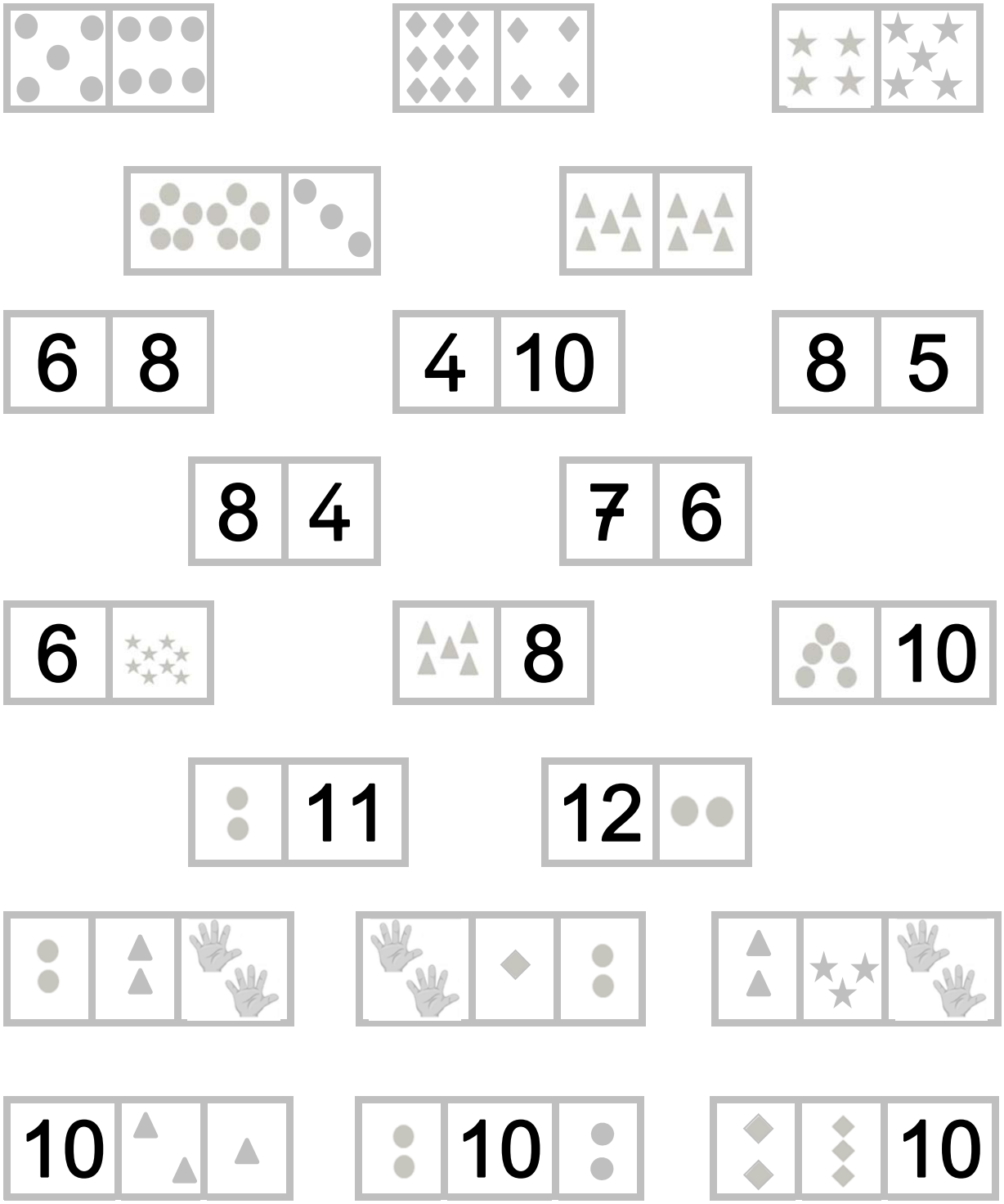

## Exercice 8

| | | | | | | |
|---|---|---|---|---|---|---|
| 5 + 3 = | 53 | 9 | 8 | 2 | 5 | 3 |
| 10 + 8 = | 19 | 108 | 10 | 8 | 18 | 2 |
| 9 - 4 = | 94 | 9 | 13 | 5 | 6 | 4 |
| 9 + 9 = | 0 | 99 | 17 | 18 | 90 | 9 |
| 50 + 50 = | 0 | 50 | 79 | 99 | 100 | 5050 |
| 10 - 2 = | 10 | 8 | 12 | 102 | 9 | 2 |
| 15 - 5 = | 11 | 155 | 10 | 15 | 20 | 5 |

## Exercice 8 (suite)

| | | | | | | |
|---|---|---|---|---|---|---|
| 20 + 30 = | 20 | 51 | 2030 | 10 | 50 | 30 |
| 18 + 4 = | 4 | 184 | 18 | 14 | 22 | 21 |
| 19 - 2 = | 19 | 21 | 192 | 18 | 17 | 2 |
| 56 - 10 = | 66 | 56 | 45 | 5610 | 46 | 10 |
| 21 + 53 = | 2153 | 32 | 74 | 21 | 53 | 75 |
| 8 + 46 = | 54 | 38 | 8 | 846 | 46 | 55 |
| 50 +10 + 8 = | 50108 | 60 | 18 | 68 | 67 | 58 |
| 35 - 15 = | 15 | 3515 | 21 | 50 | 20 | 35 |
| 33 - 5 = | 28 | 33 | 38 | 5 | 335 | 29 |

# SÉQUENCE 3

# FRANÇAIS

# Exercice 9

Nathan et Chloé voudraient bien se baigner dans la petite rivière qui coule au fond de leur jardin. Alors ils décident de construire un barrage. Ils apportent des cailloux et des branches. Ils les entassent les uns sur les autres. Ils ont presque fini quand maman appelle : « Venez goûter, mes petits castors ! »

**1- Où sont Nathan et Chloé ?**

| | | | |
|---|---|---|---|
| à l'école | chez eux | au cinéma | à la piscine |

**2- Quand cette histoire se passe-t-elle ?**

| | | | |
|---|---|---|---|
| l'après-midi | le matin | le soir | la nuit |

**3- Pourquoi la maman appelle-t-elle les enfants ses petits castors ?**

| | | | |
|---|---|---|---|
| Parce qu'ils sont poilus. | Parce qu'ils ont de grandes dents. | Parce qu'ils vont manger du poisson au goûter. | Parce qu'ils font des barrages. |

**4- Pourquoi construisent-ils un barrage ?**

| | | | |
|---|---|---|---|
| Pour pêcher. | Pour boire l'eau. | Pour se baigner. | Pour passer le temps. |

# Exercice 10

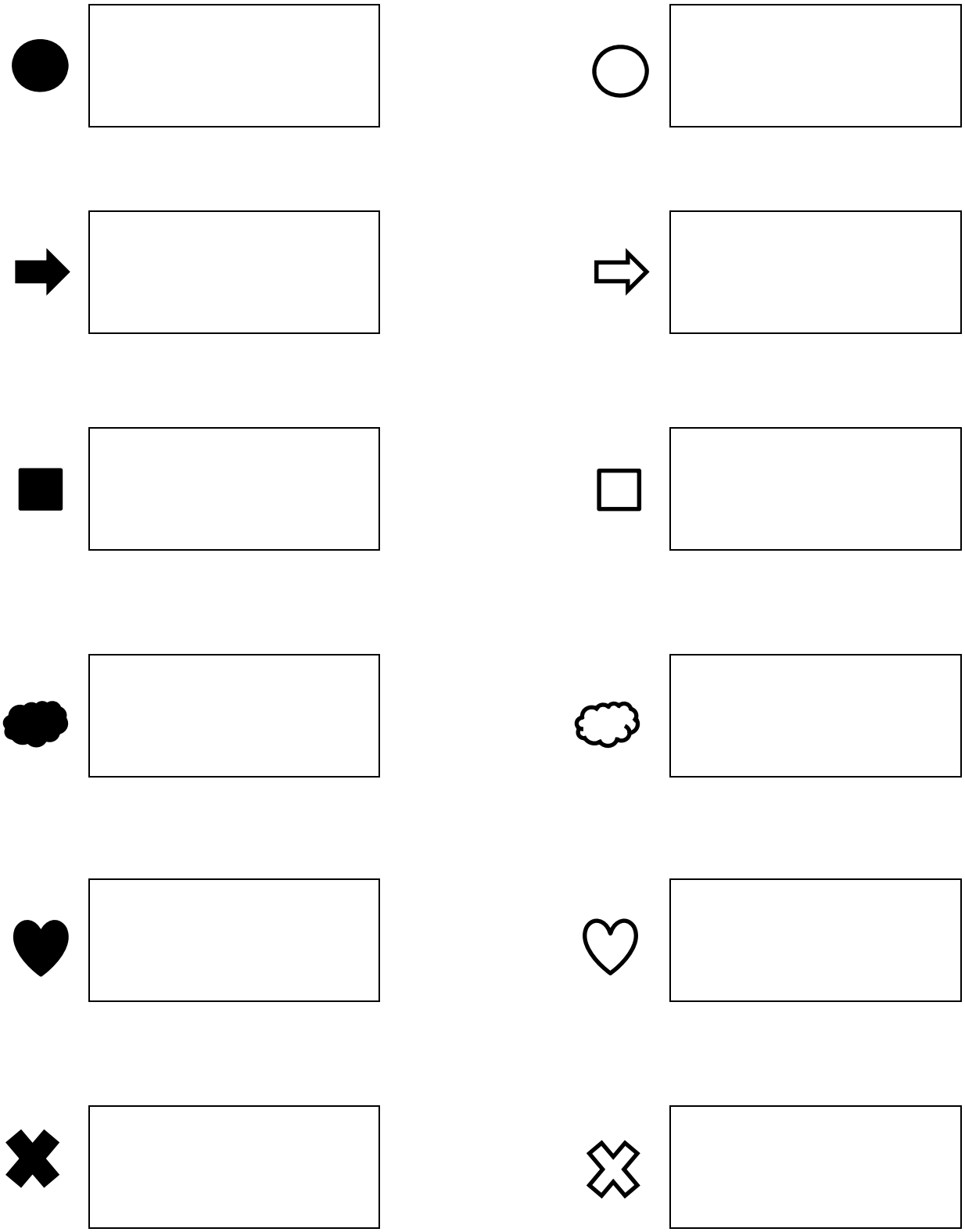

# Exercice 11

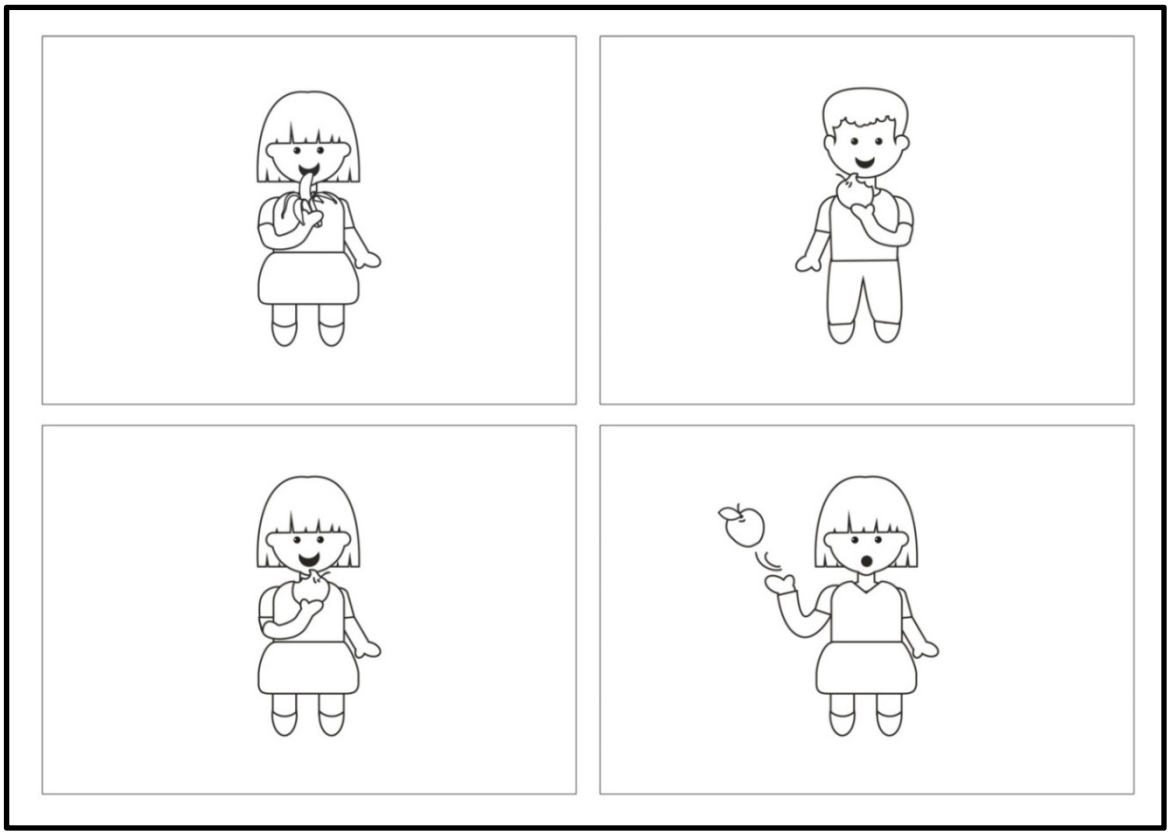

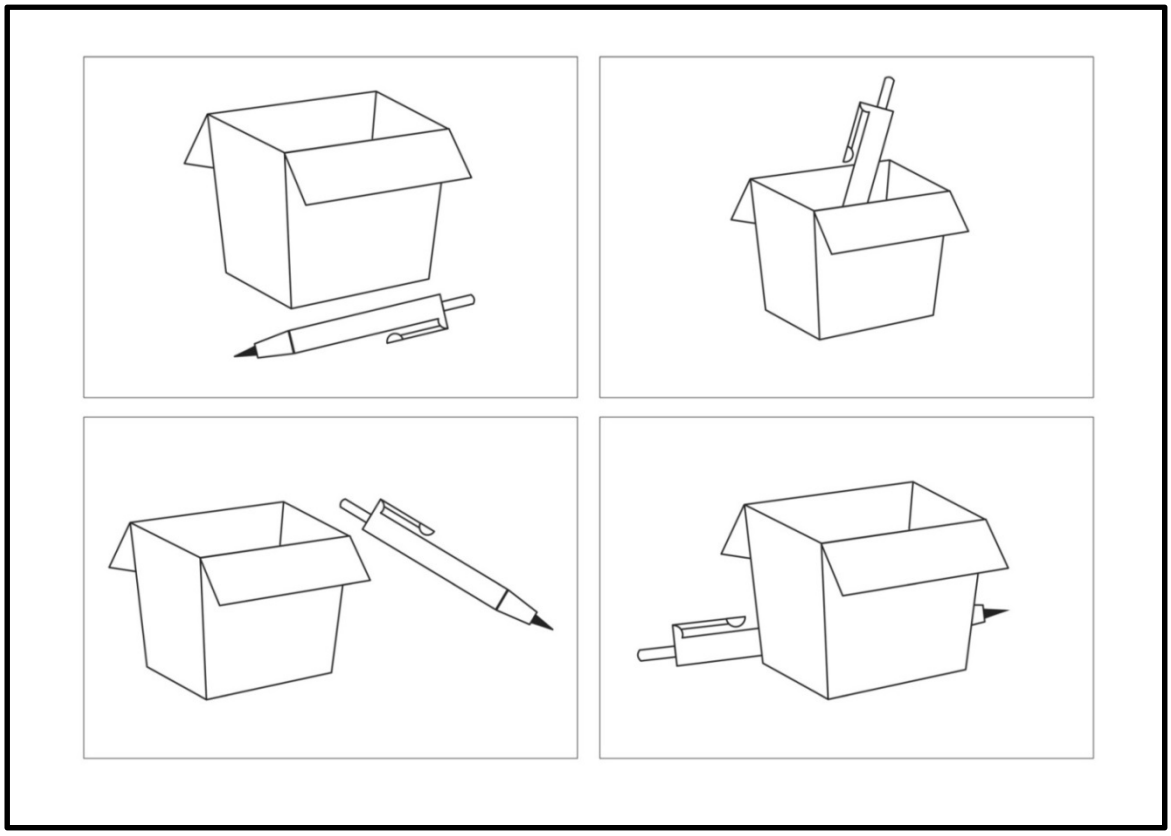

# Exercice 11 (suite)

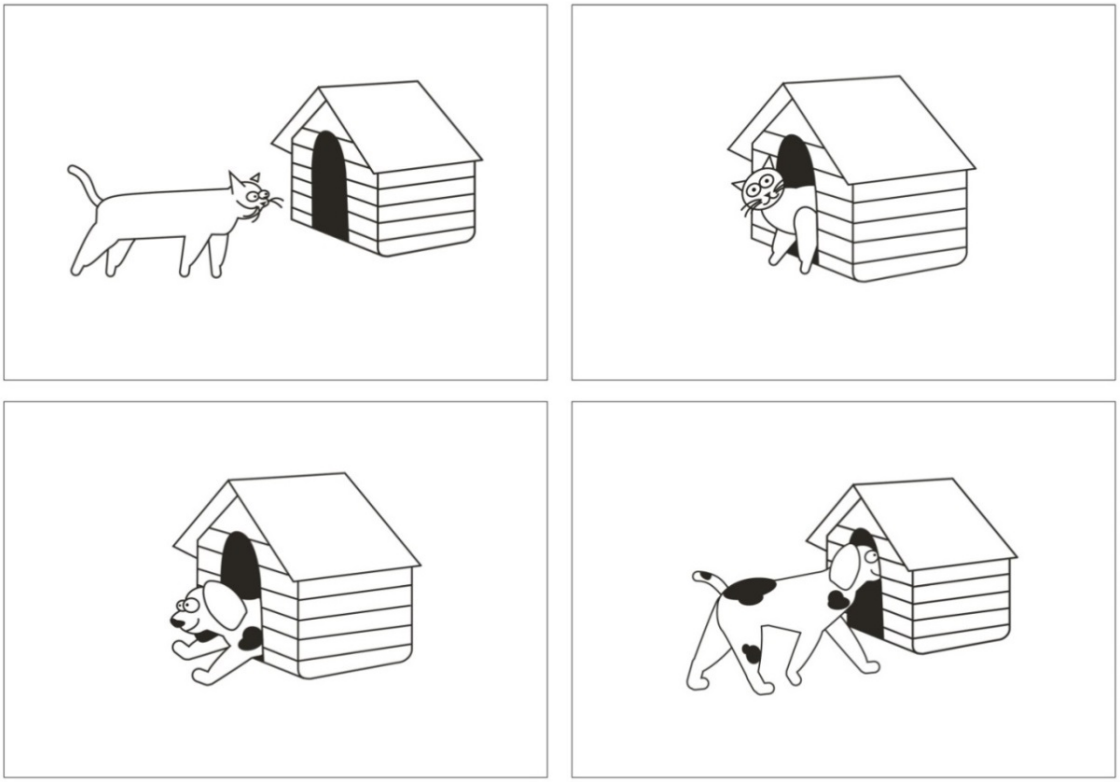

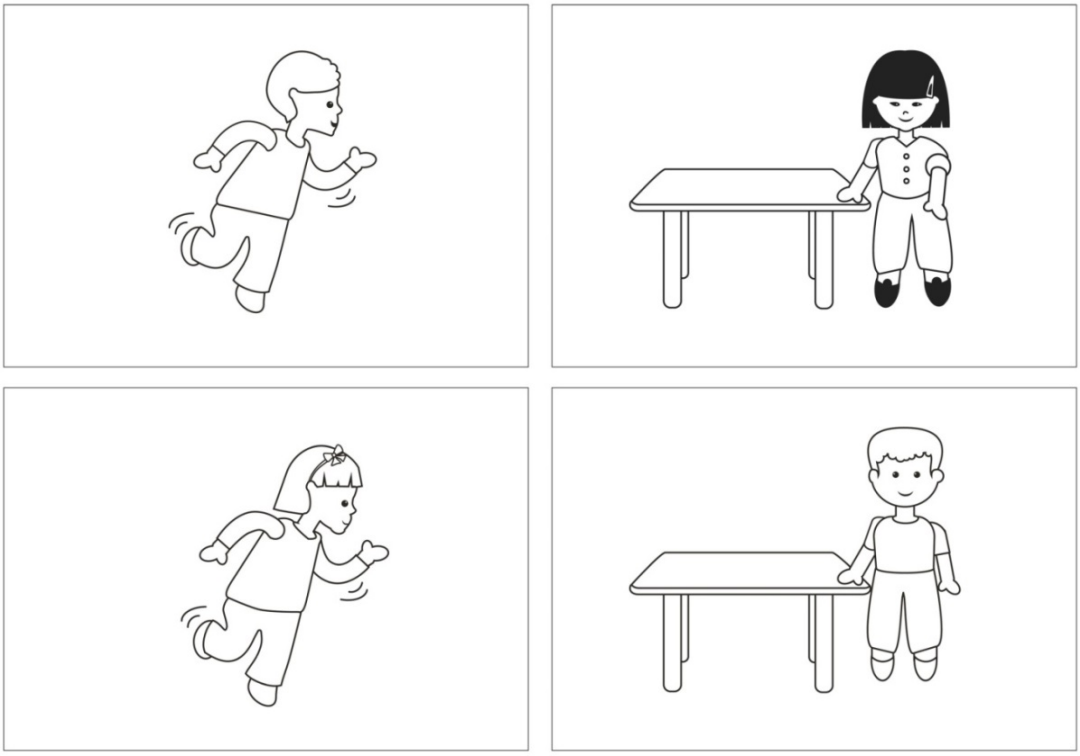

# Exercice 11 (suite)

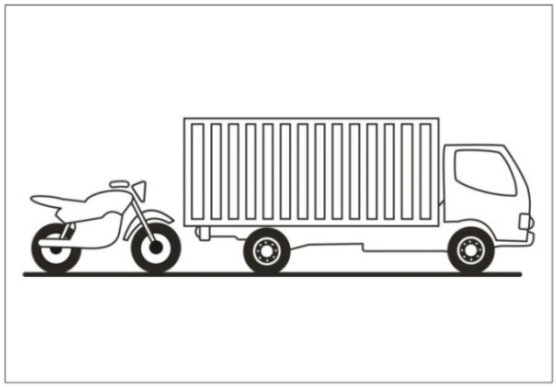

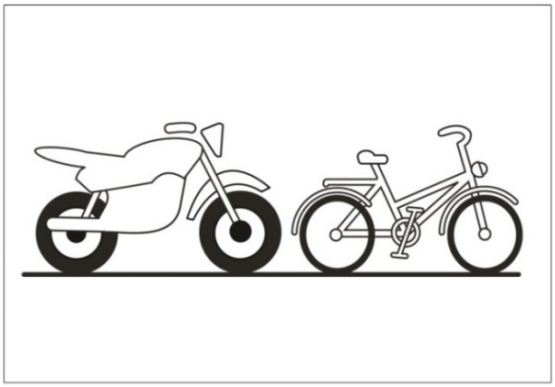

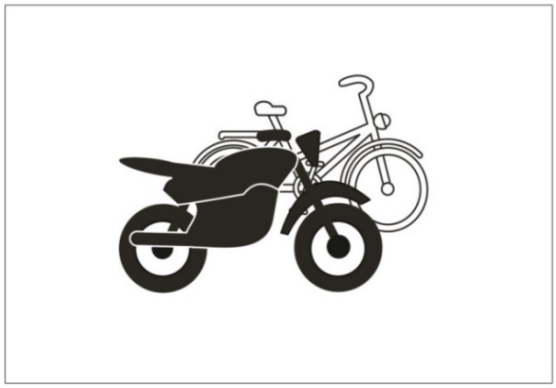

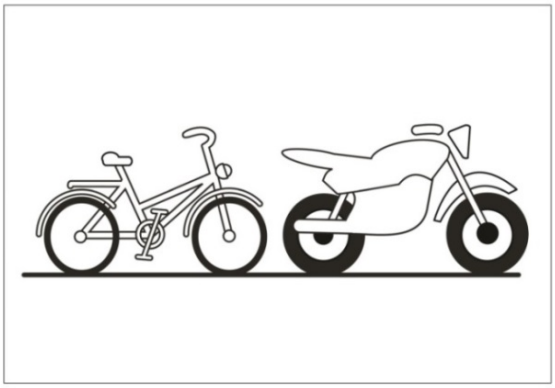

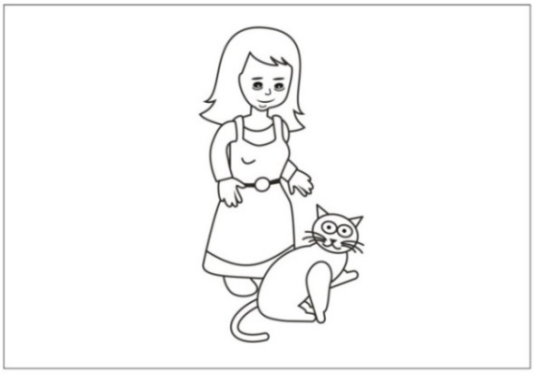

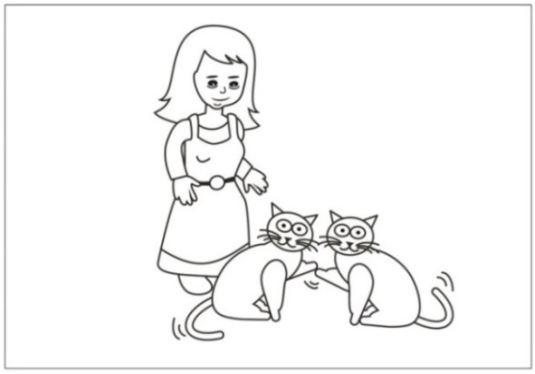

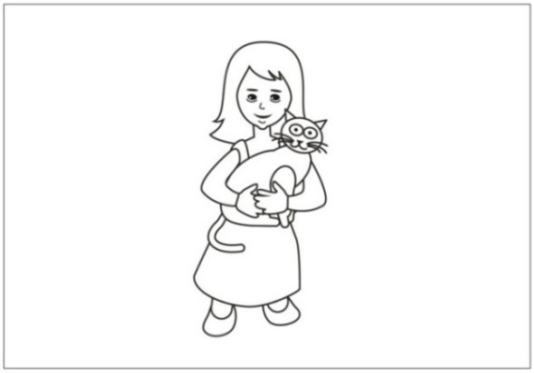

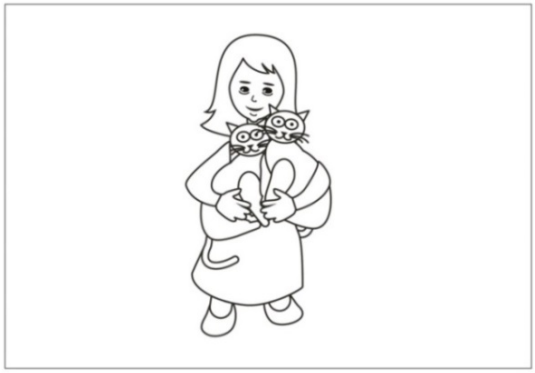

# Exercice 11 (suite)

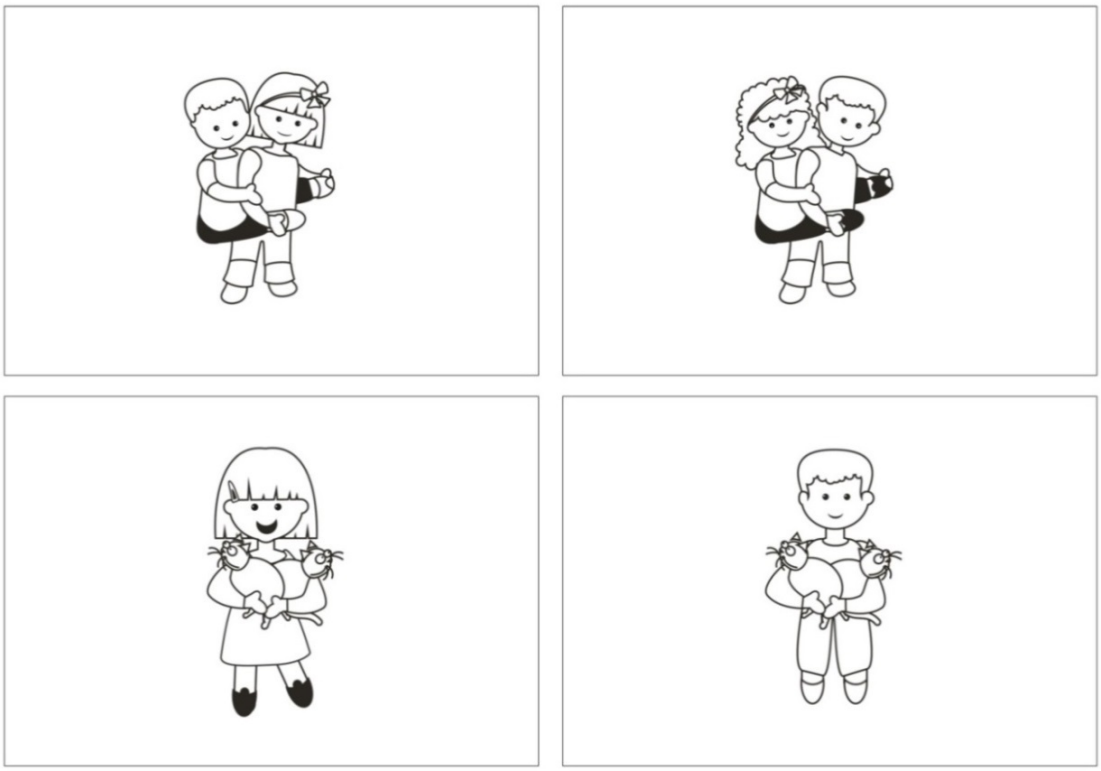

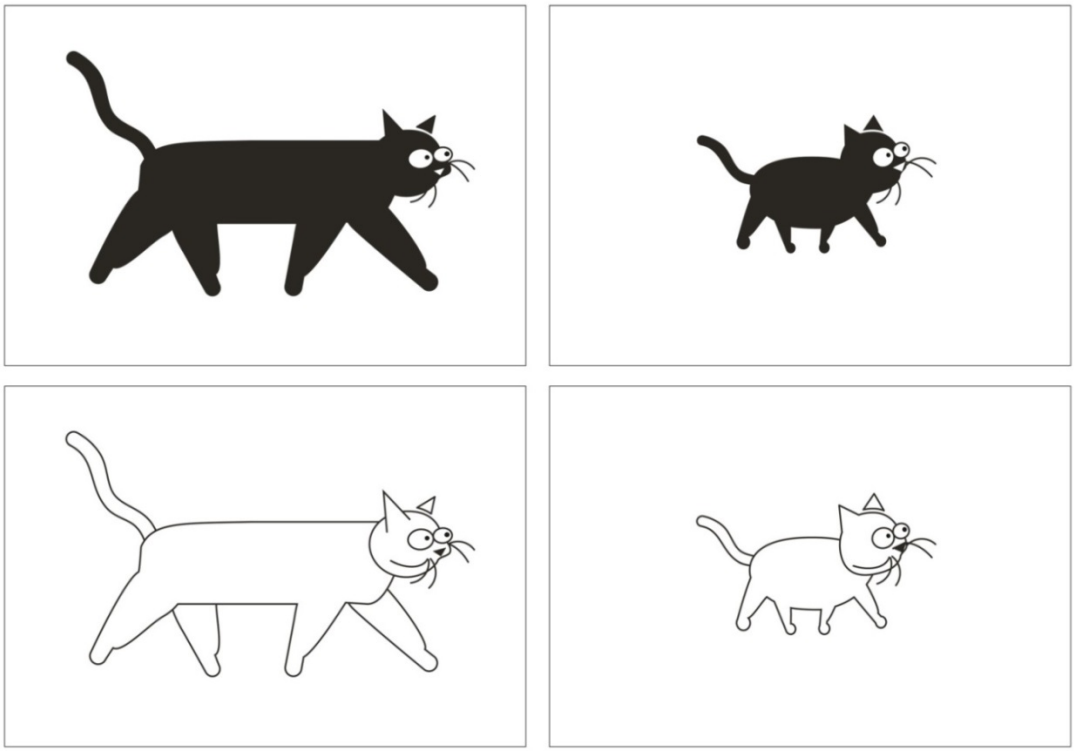

# Exercice 11 (suite)

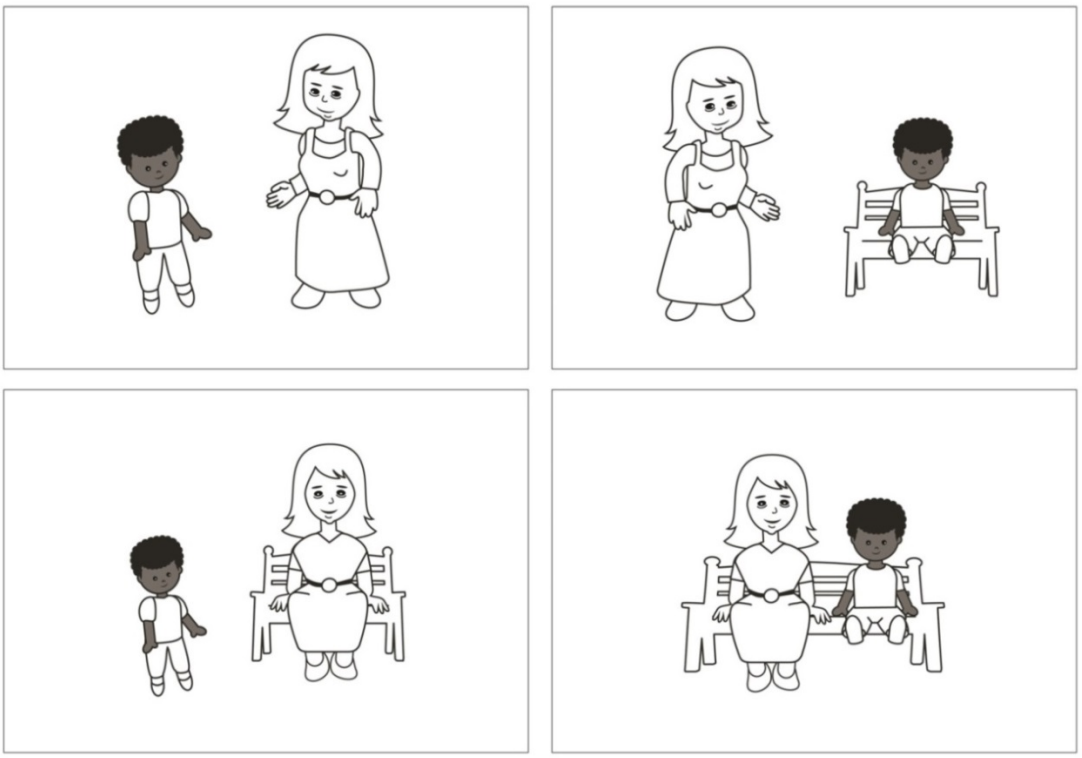

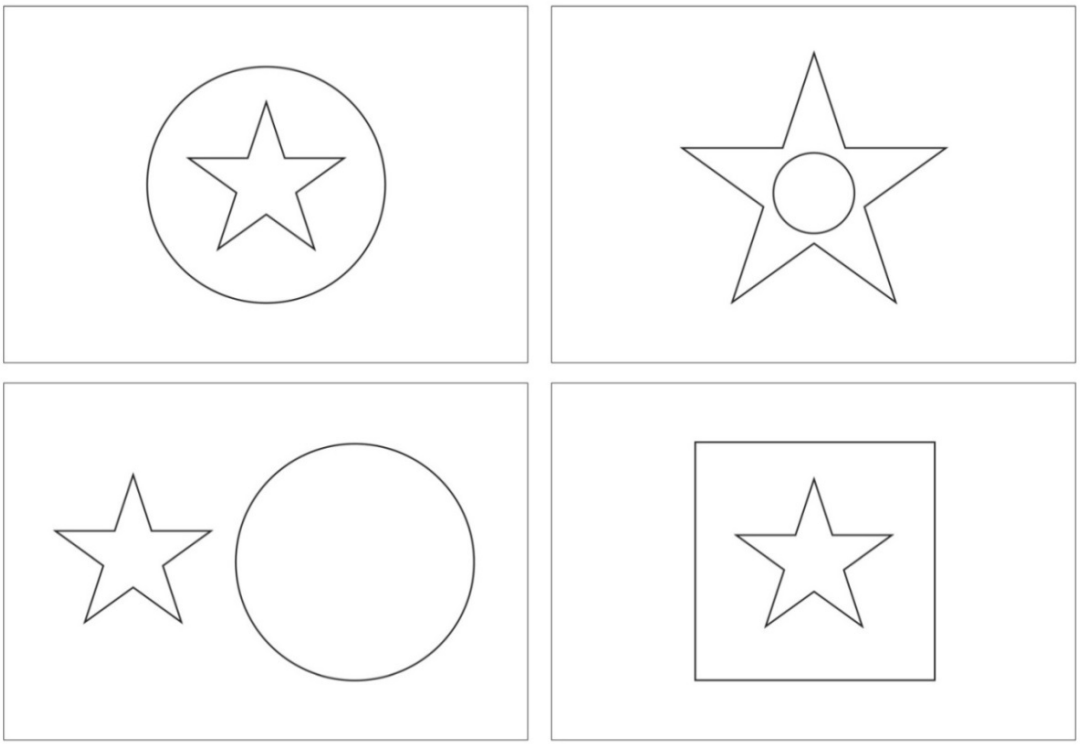

# Exercice 11 (suite)

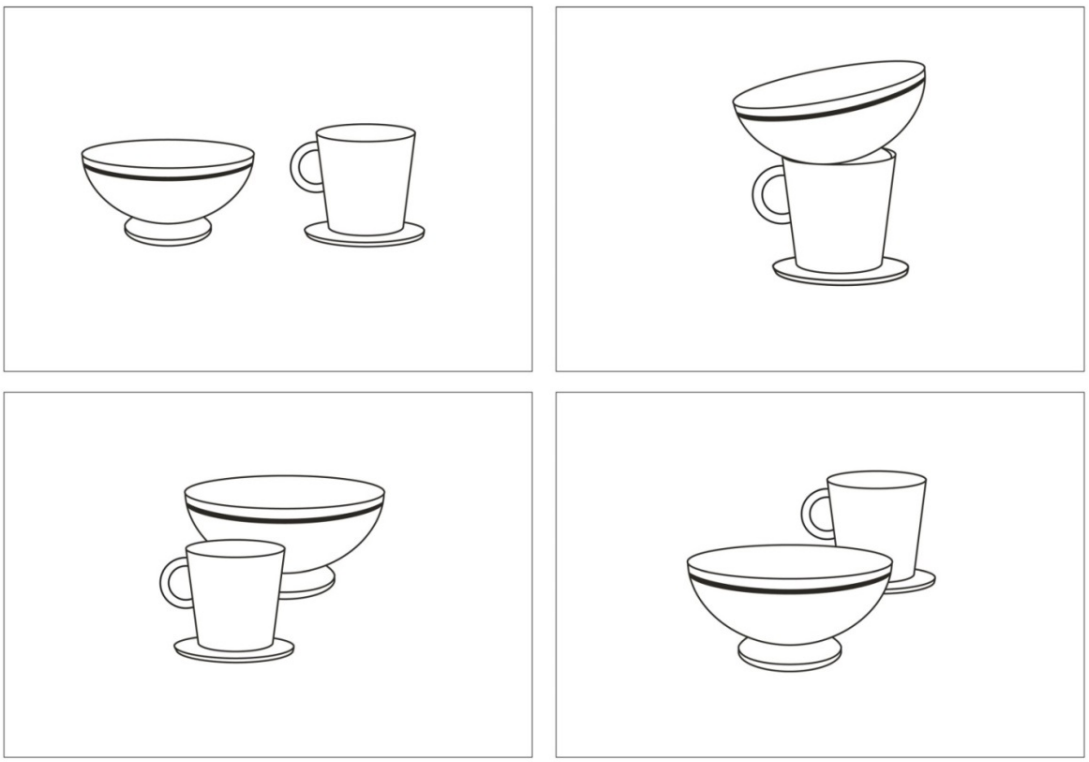

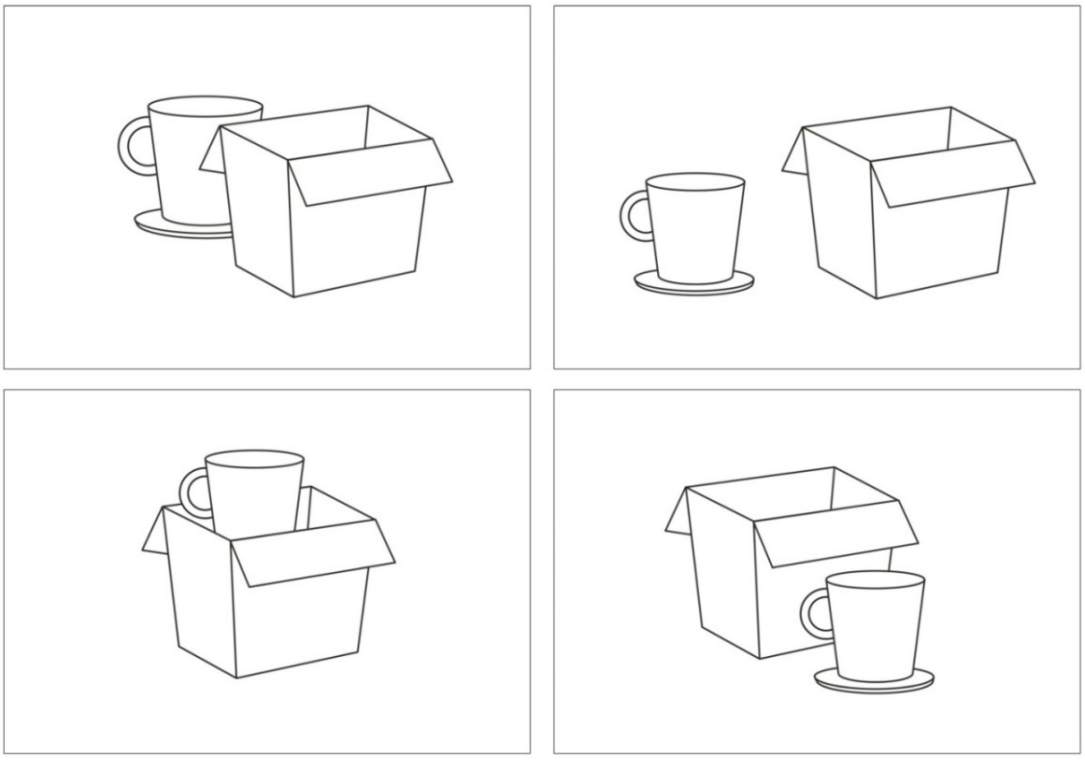

# Exercice 11 (suite)

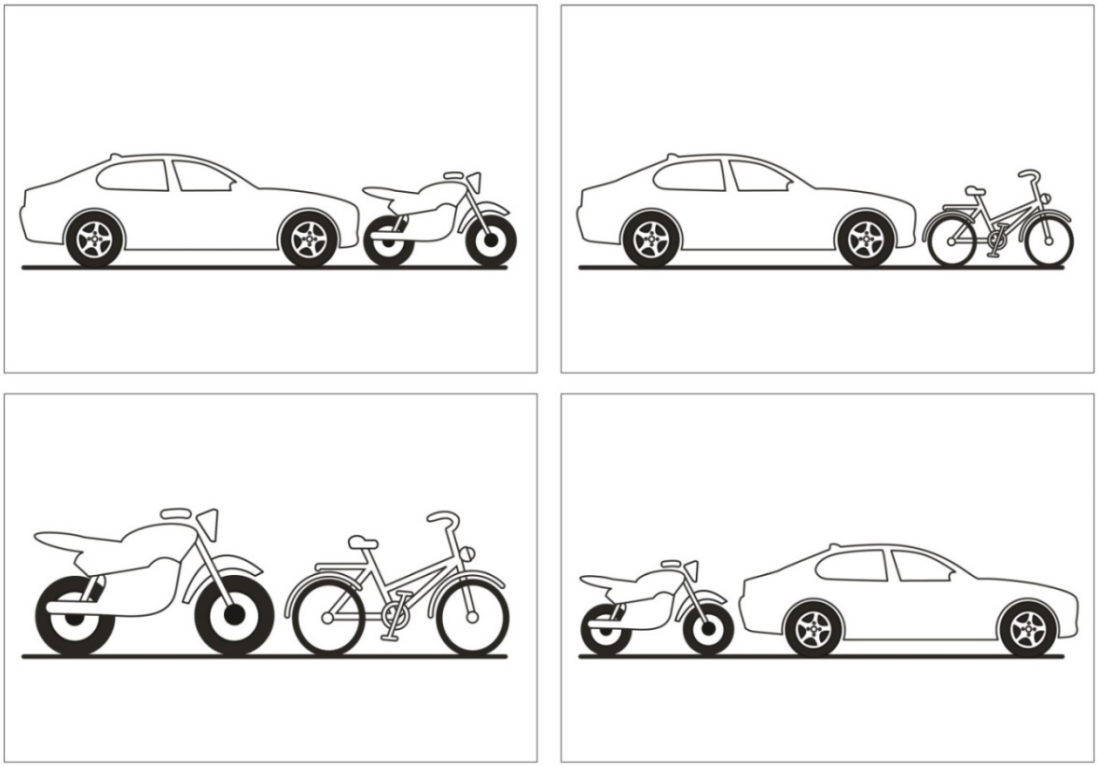

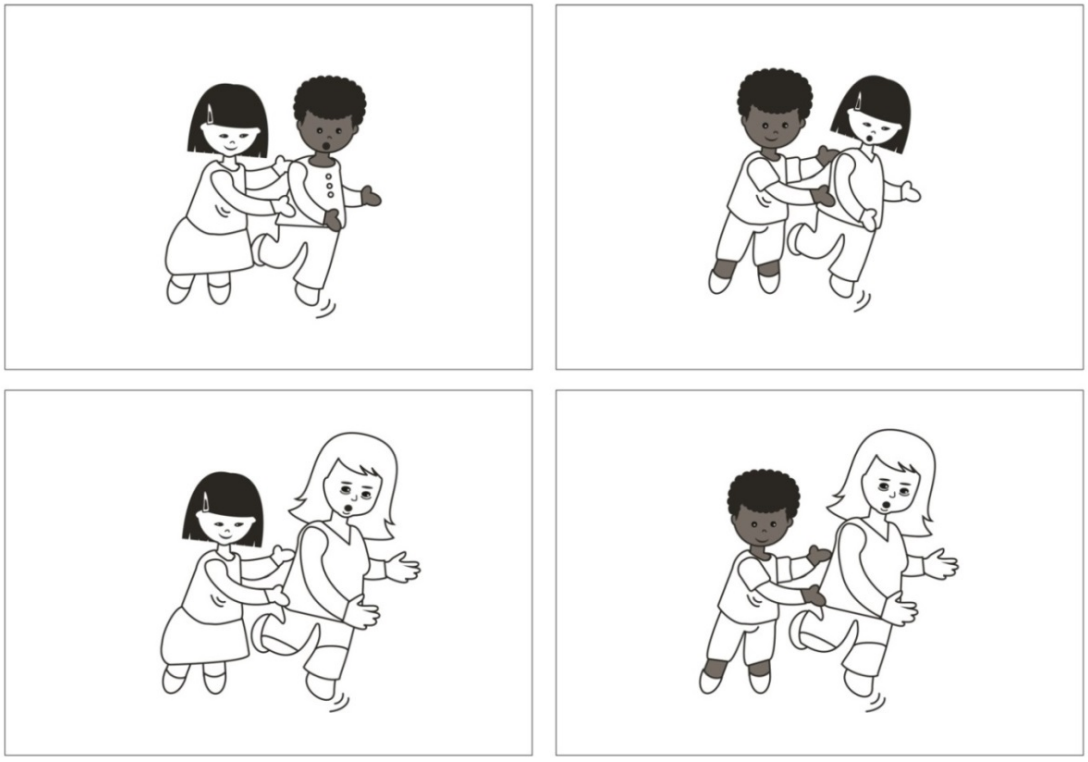

# Exercice 11 (suite)

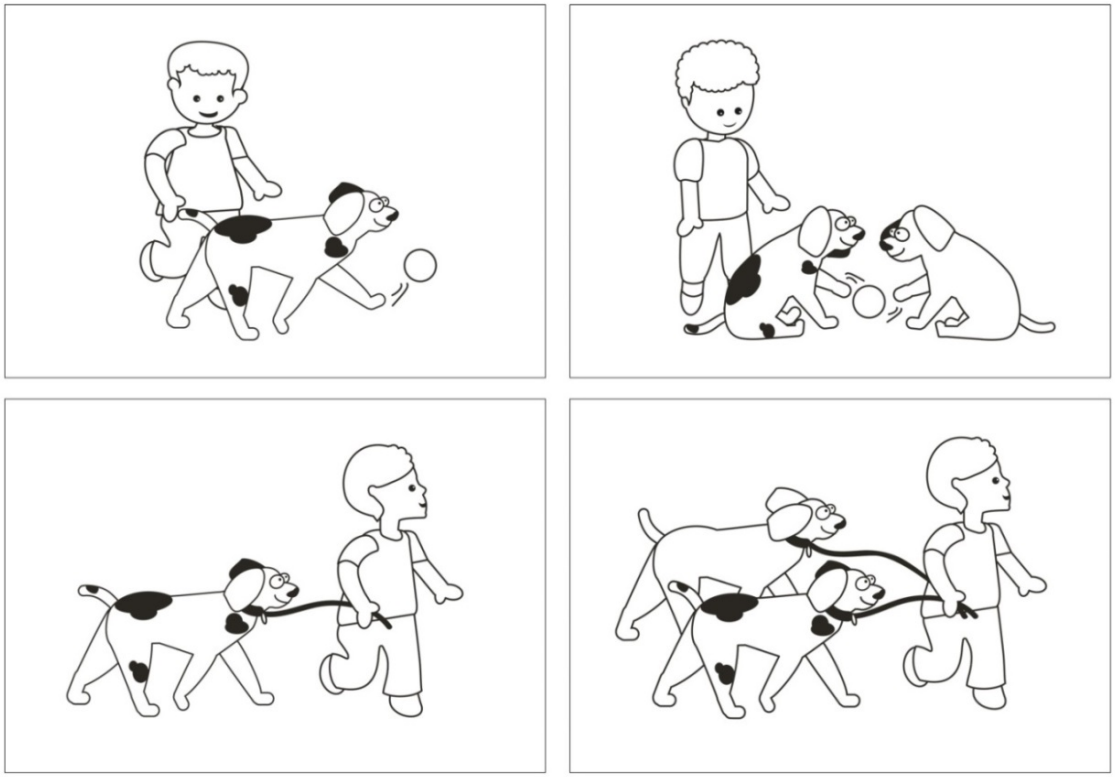

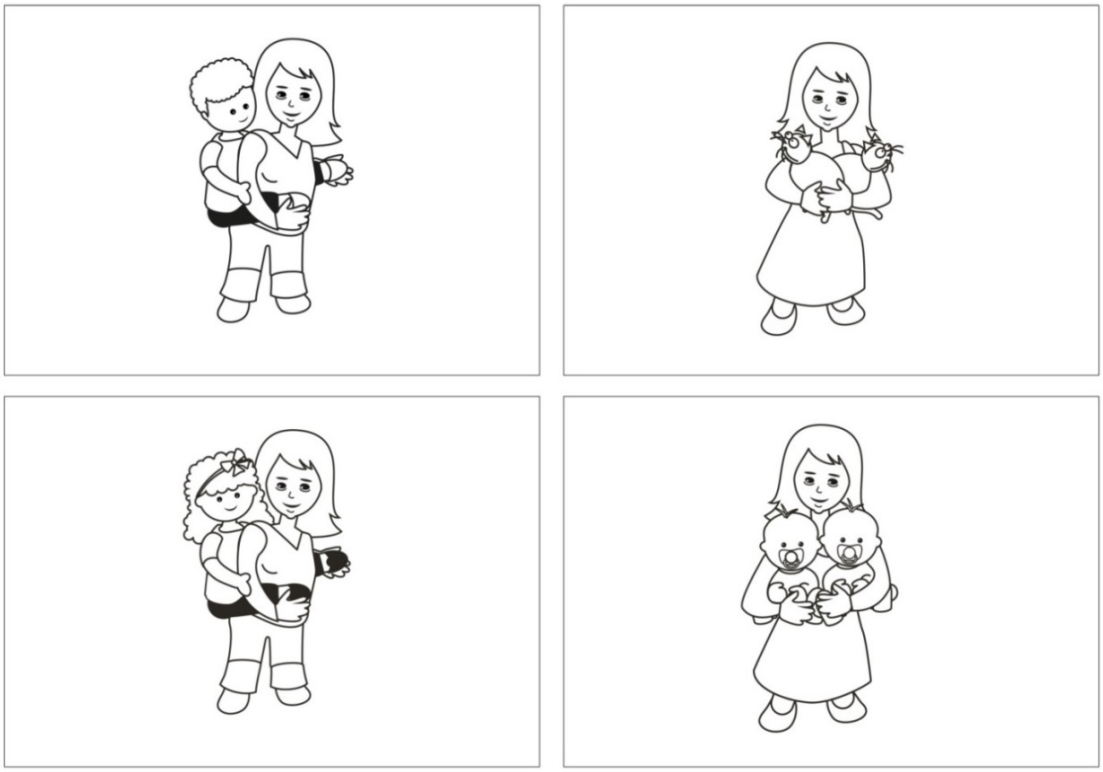

# Exercice 11 (suite)

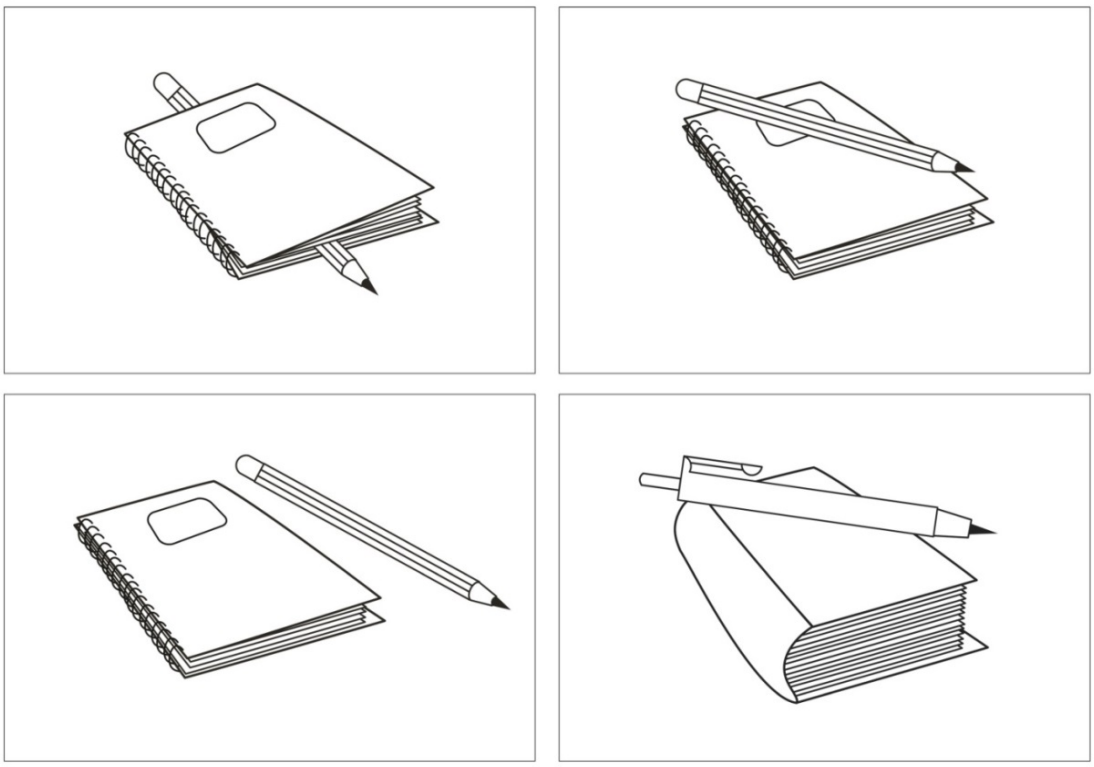

# SÉQUENCE 4

# MATHÉMATIQUES

## Exercice 12

| | | | | | | |
|---|---|---|---|---|---|---|
| ● | 5 | 6 | 3 | 2 | 7 | 8 |
| ○ | 6 | 4 | 3 | 5 | 2 | 1 |
| ➡ | 7 | 8 | 4 | 6 | 3 | 1 |
| ⇨ | 1 | 9 | 5 | 7 | 4 | 8 |
| ■ | 9 | 7 | 8 | 4 | 2 | 6 |
| □ | 4 | 3 | 12 | 11 | 7 | 10 |

## Exercice 12 (suite)

| | | | | | | |
|---|---|---|---|---|---|---|
| ● | 13 | 2 | 14 | 8 | 6 | 15 |
| ○ | 15 | 7 | 2 | 17 | 9 | 13 |
| ♥ | 11 | 6 | 9 | 4 | 10 | 2 |
| ♡ | 13 | 8 | 14 | 3 | 5 | 12 |
| ✖ | 8 | 15 | 16 | 1 | 14 | 7 |

## Exercice 13

15 3 12 10 9 8

7 14 21 25 29 30

## Exercice 13 (suite)

➡

4 30 3 21 7 10

# Exercice 14

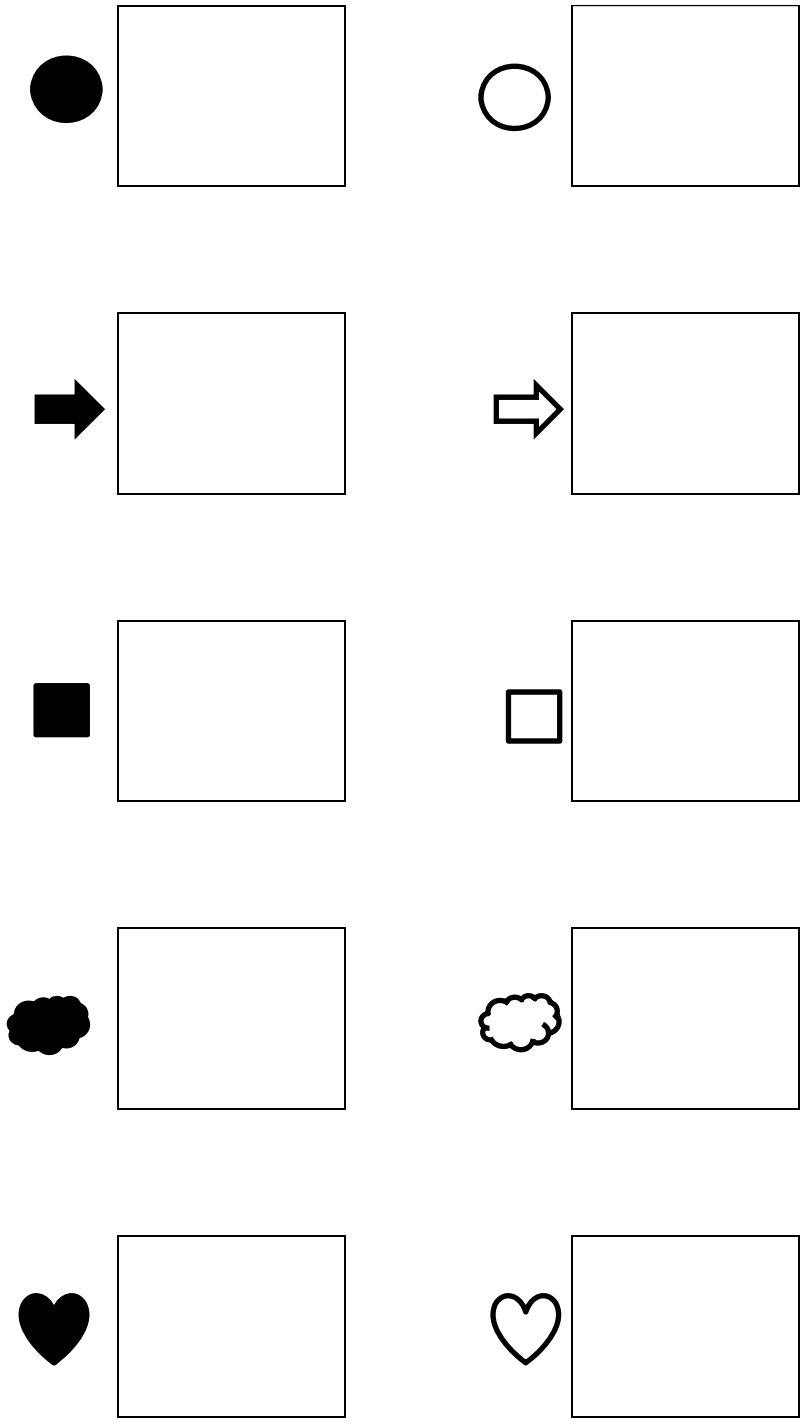

## Exercice 15

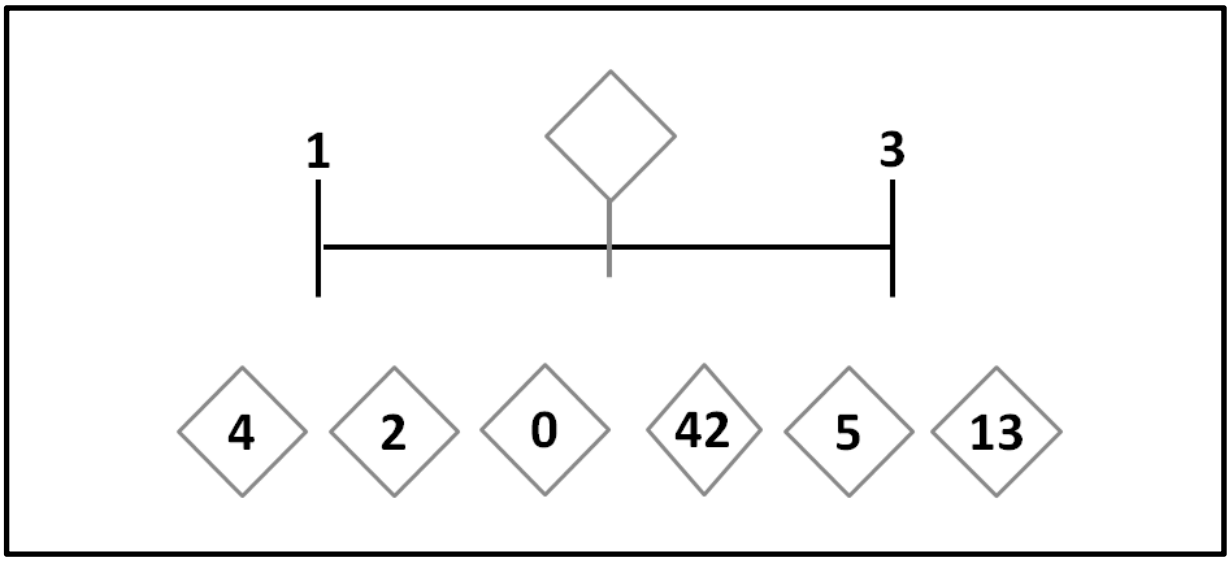


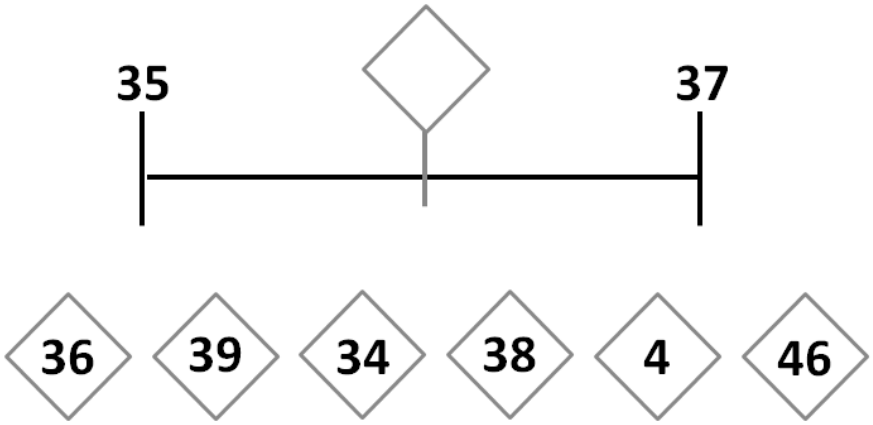


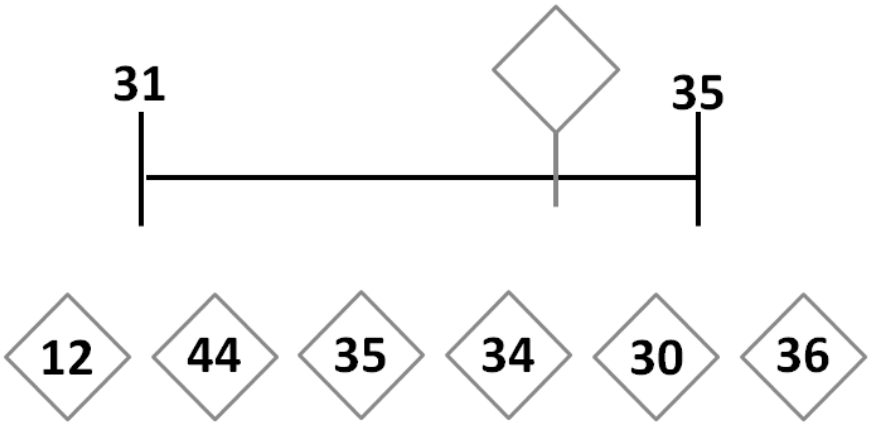

## Exercice 15 (suite)

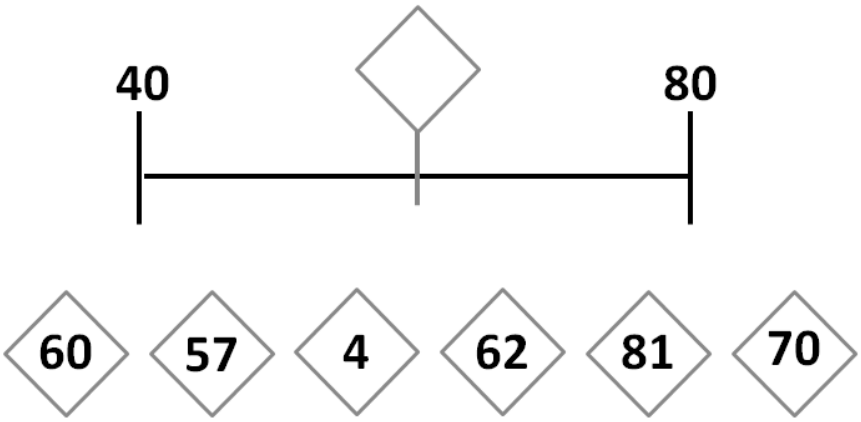


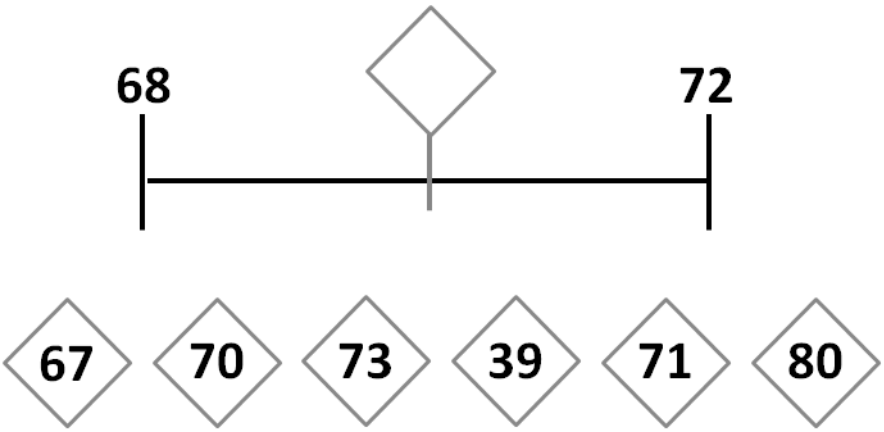


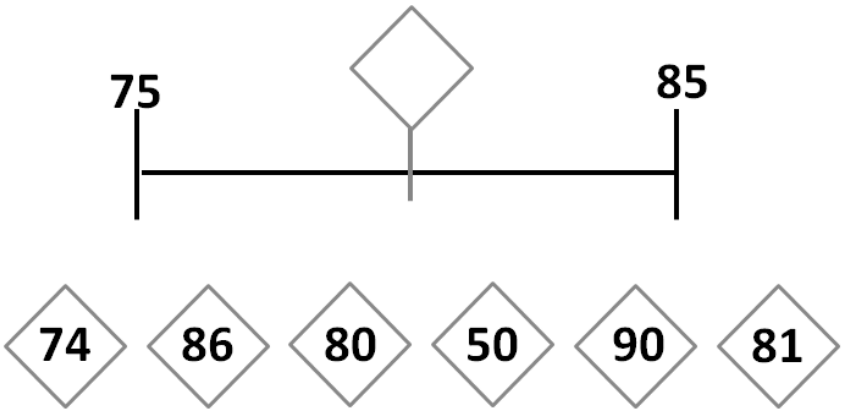

# Exercice 15 (suite)

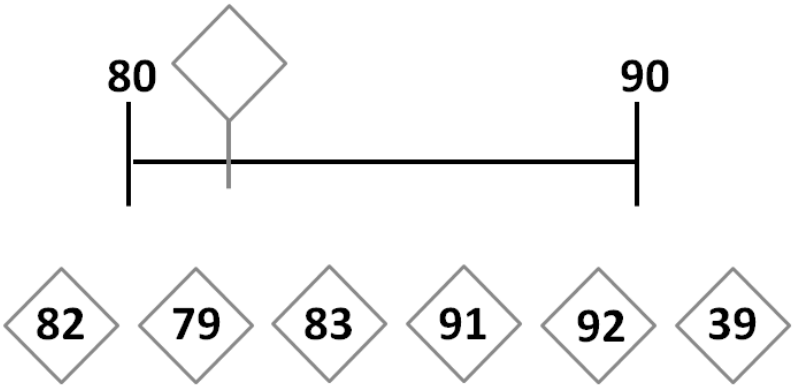


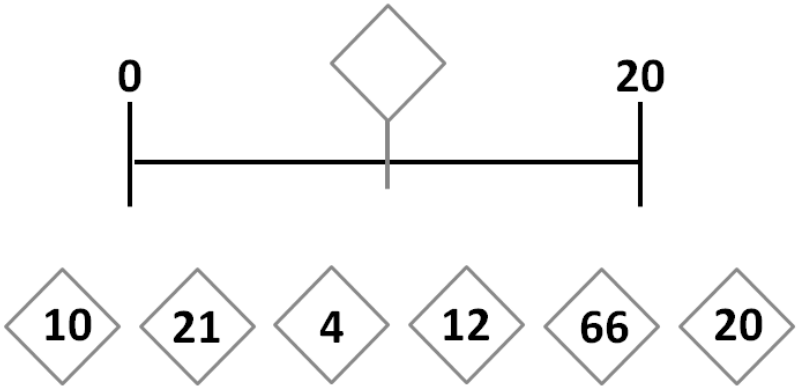


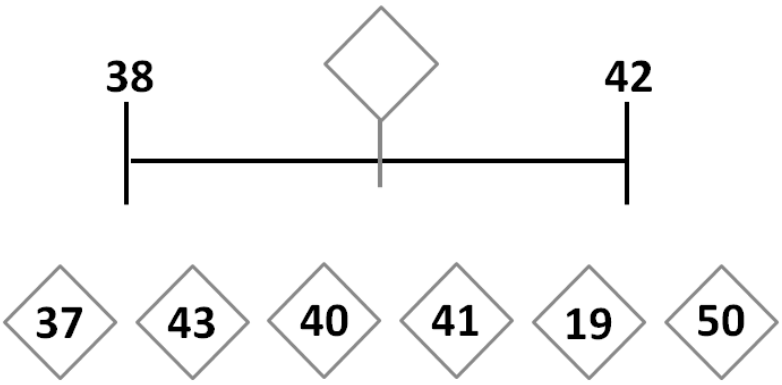

# Exercice 15 (suite)

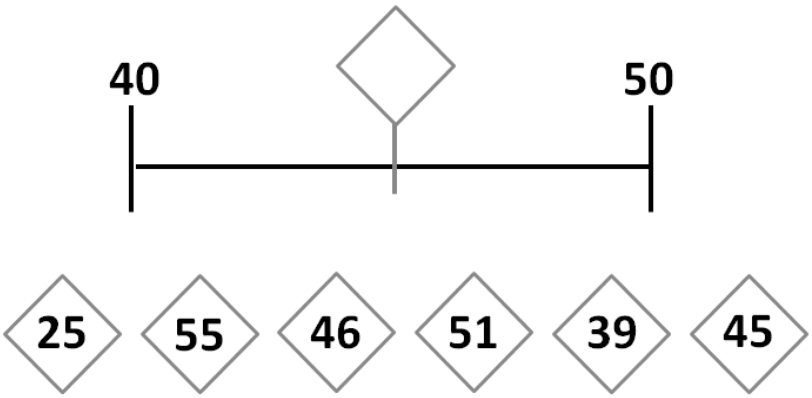


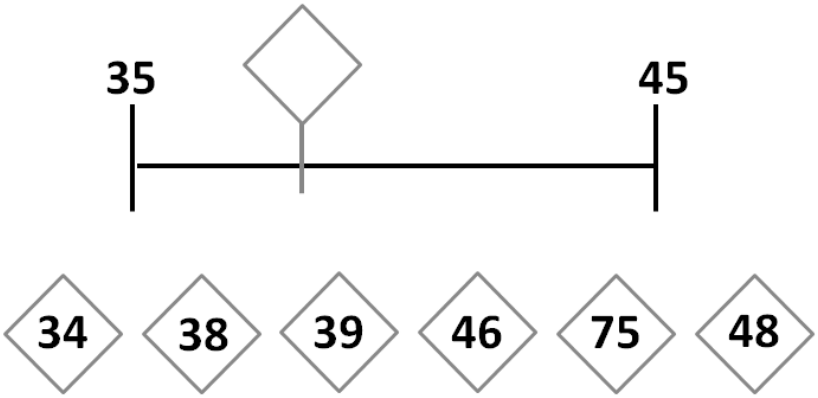


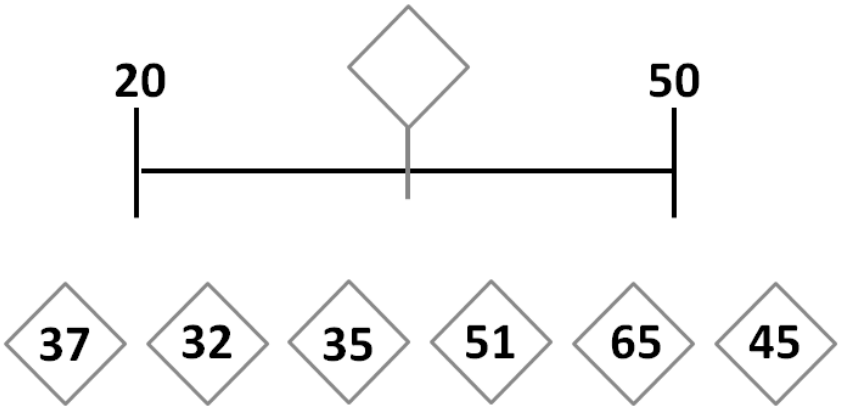

## Exercice 15 (suite)

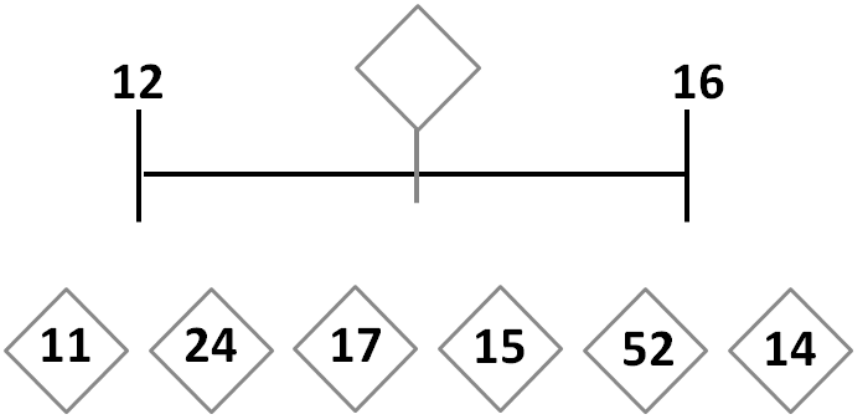


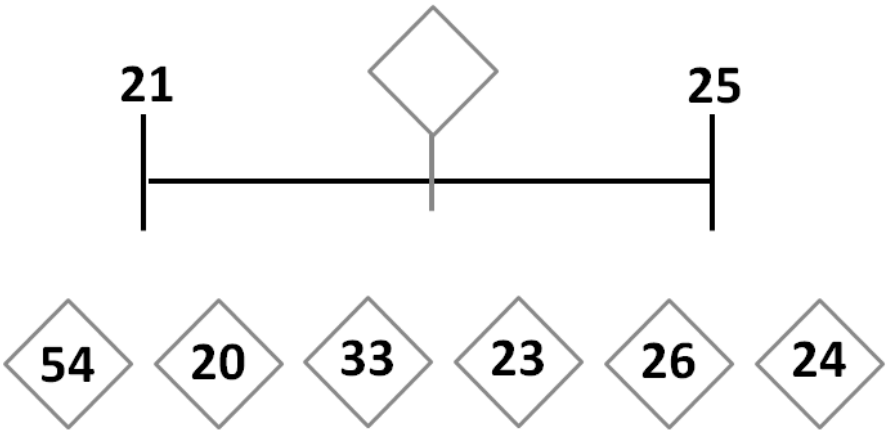


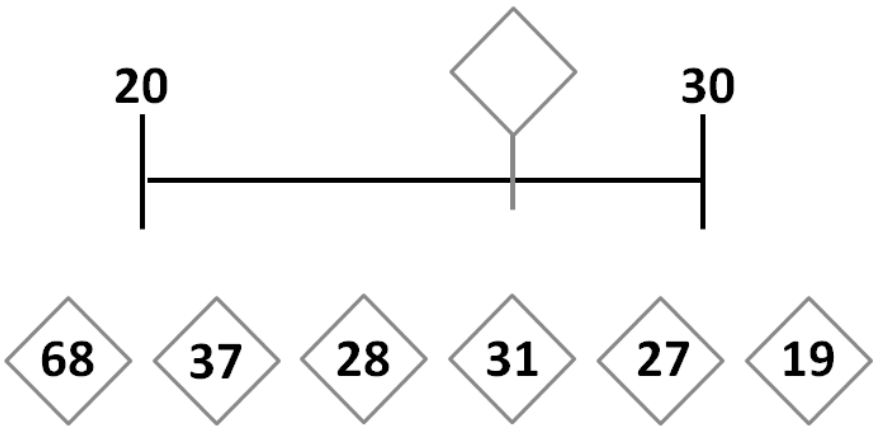

# Exercice 15 (suite)

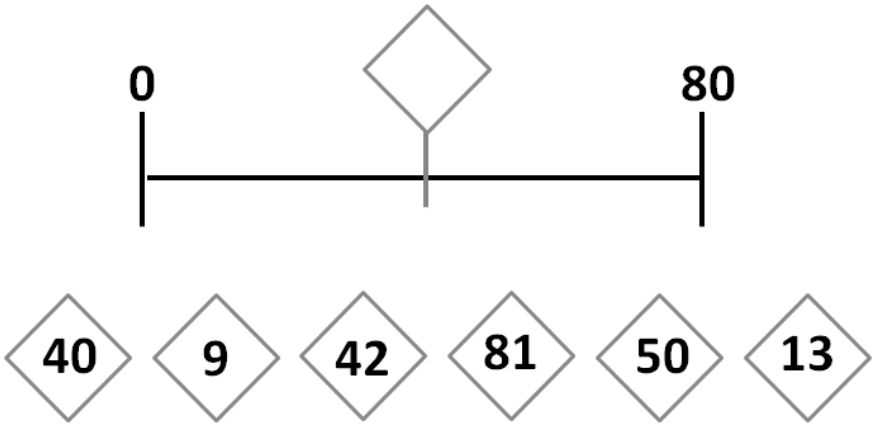

# Exercice 16

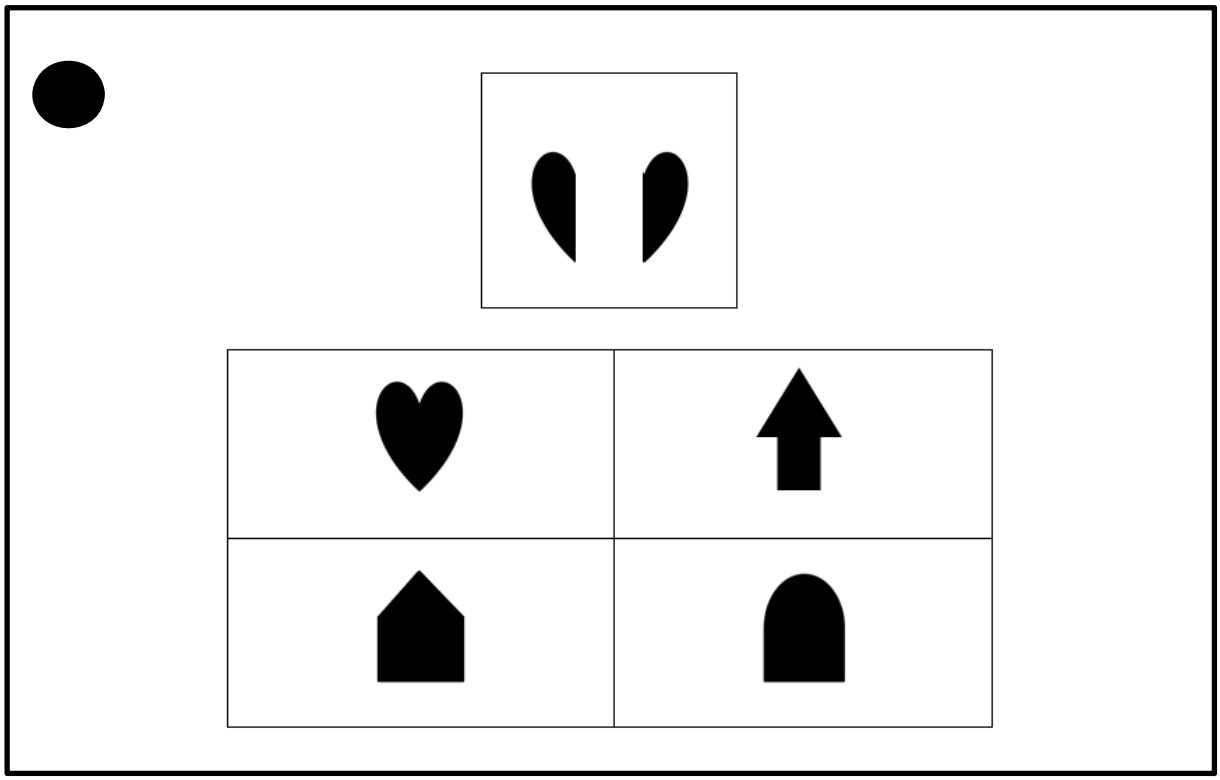

# Exercice 16 (suite)

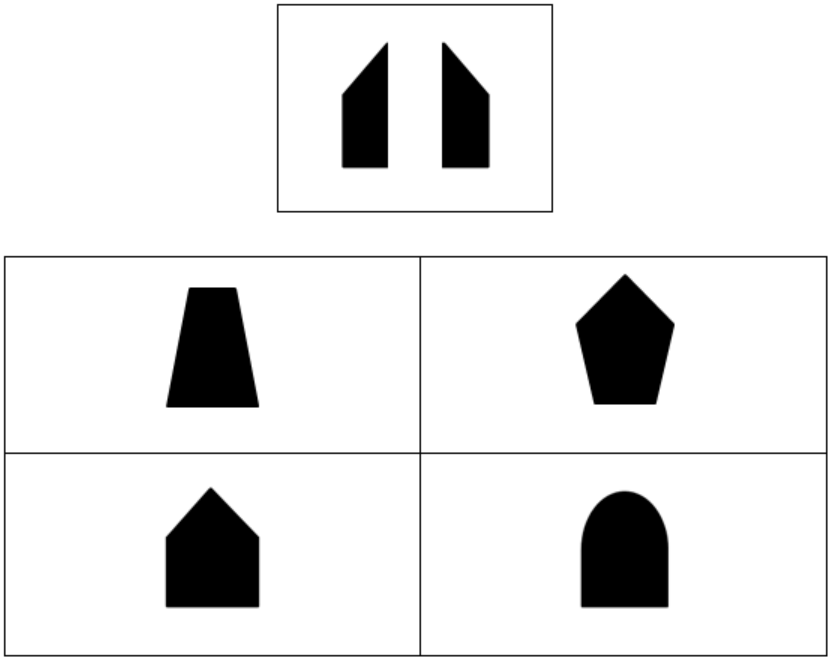

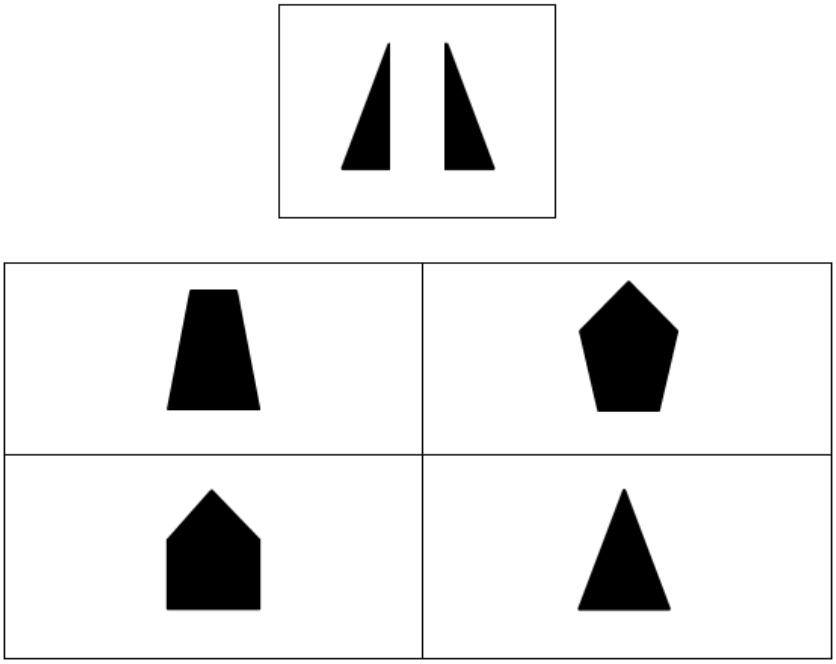

# Exercice 16 (suite)

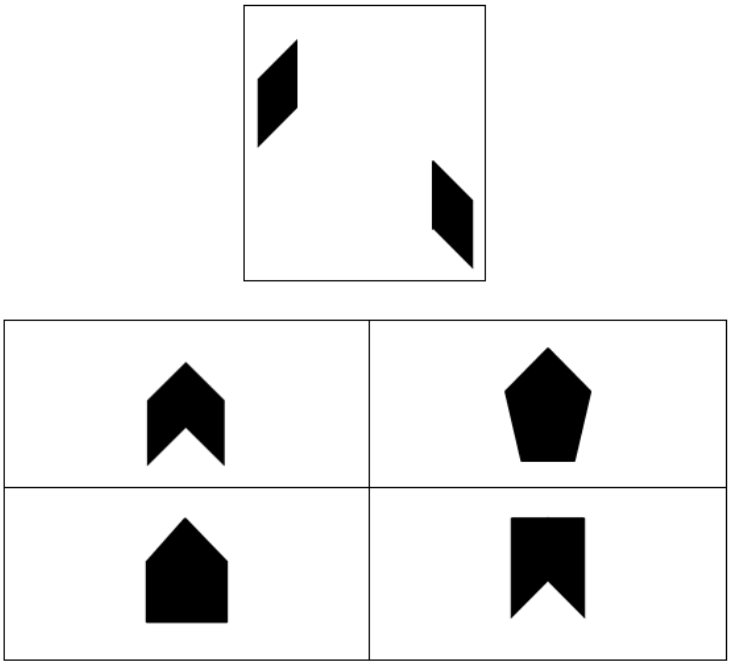

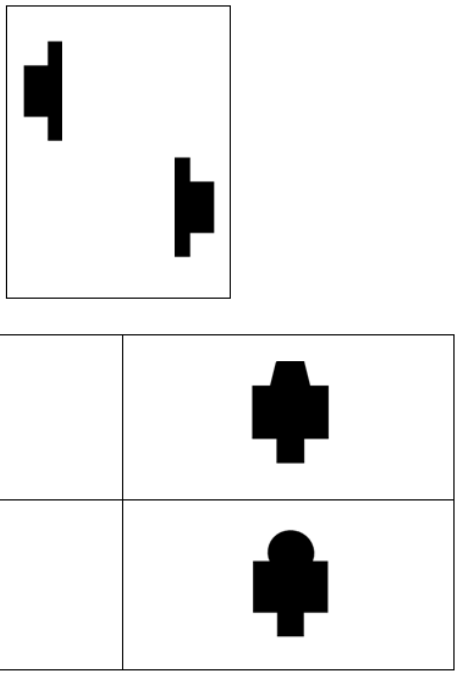

# Exercice 16 (suite)

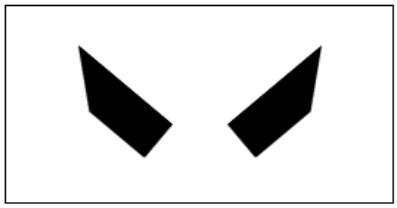

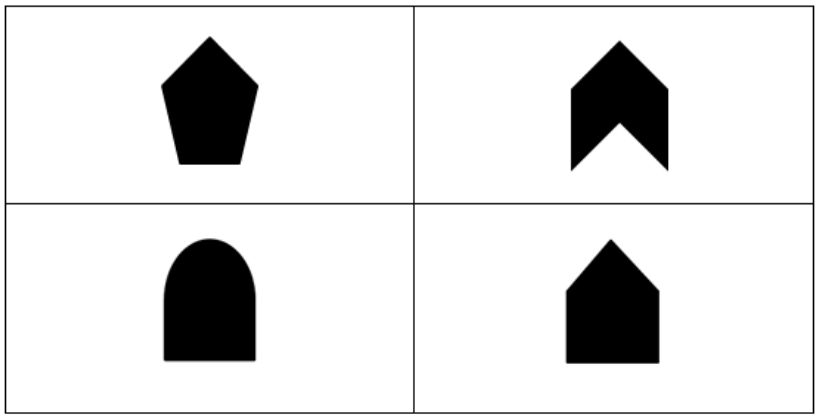

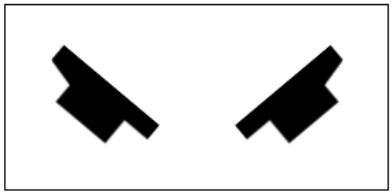

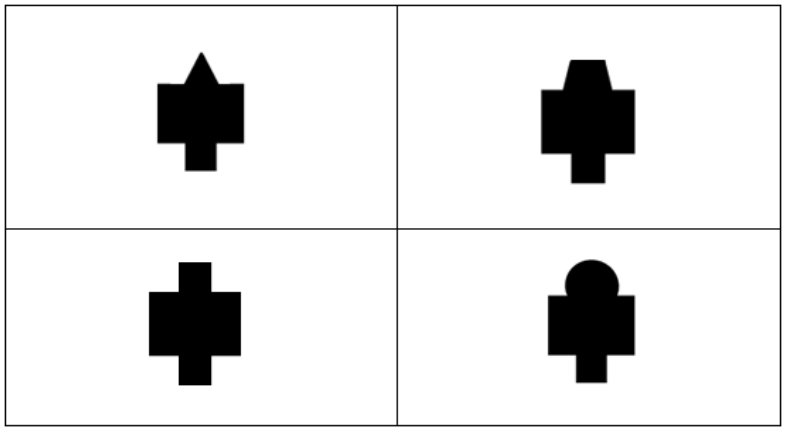

# Exercice 16 (suite)

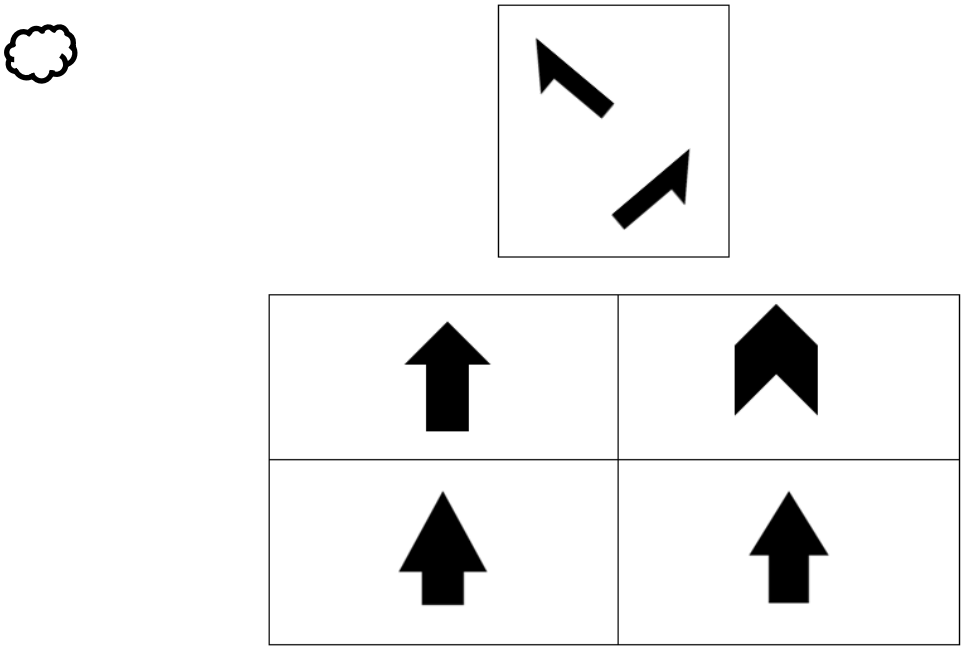

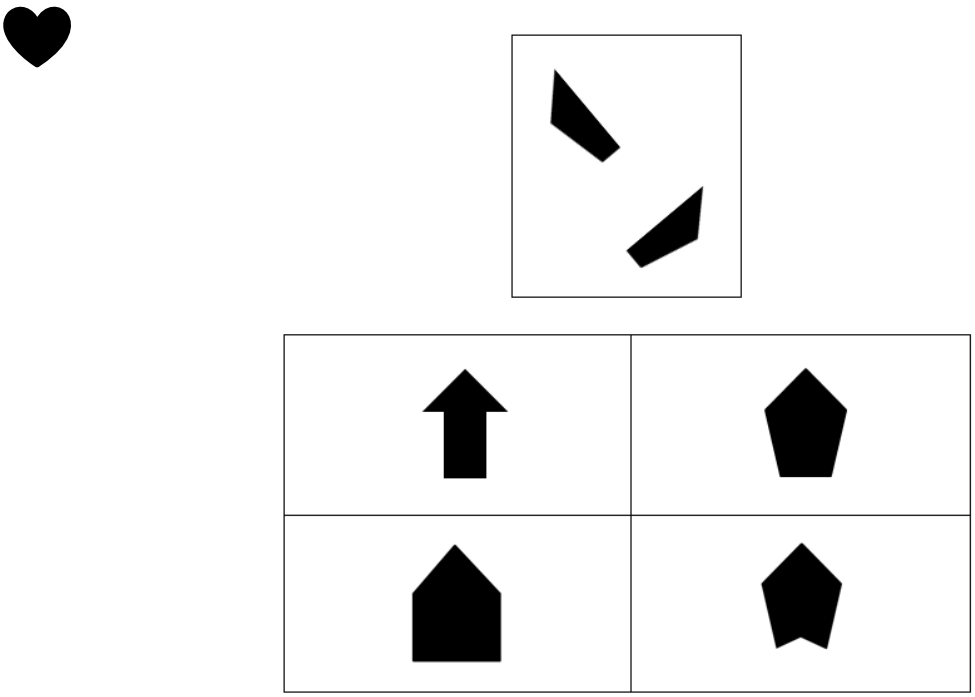

# SÉQUENCE 5

# FRANÇAIS

## ÉPREUVES INDIVIDUELLES

### FEUILLES DE COTATION

# Exercice 17

[Démarrer le chronomètre.]

[Dans le tableau :
- Cocher la case si le mot est correctement lu ;

Dans les cases (page 58 du cahier de l'élève) :
- Reporter le temps si l'élève termine en moins de 60 secondes ;
- Écrire le nombre de mots lus par l'élève en une minute ;
- Calculer le score de fluence.

Remarque : si l'élève ne réussit pas à lire plus de 4 mots parmi les 10 premiers (2 lignes) ne pas poursuivre la lecture.]

| | mot n°1 | mot n°2 | mot n°3 | mot n°4 | mot n°5 |
|---|---|---|---|---|---|
| Ligne 1 | à ☐ 1 | où ☐ 2 | la ☐ 3 | au ☐ 4 | tu ☐ 5 |
| Ligne 2 | un ☐ 1 | il ☐ 2 | été ☐ 3 | on ☐ 4 | mur ☐ 5 |
| Ligne 3 | ni ☐ 1 | sur ☐ 2 | qui ☐ 3 | vélo ☐ 4 | par ☐ 5 |
| Ligne 4 | feu ☐ 1 | ce ☐ 2 | peur ☐ 3 | ami ☐ 4 | moto ☐ 5 |
| Ligne 5 | peau ☐ 1 | lune ☐ 2 | gare ☐ 3 | lire ☐ 4 | bon ☐ 5 |
| Ligne 6 | mardi ☐ 1 | col ☐ 2 | avril ☐ 3 | roi ☐ 4 | faire ☐ 5 |
| Ligne 7 | facile ☐ 1 | cheval ☐ 2 | vrai ☐ 3 | ligne ☐ 4 | porte ☐ 5 |
| Ligne 8 | autre ☐ 1 | loup ☐ 2 | soir ☐ 3 | page ☐ 4 | raisin ☐ 5 |
| Ligne 9 | car ☐ 1 | sucre ☐ 2 | chat ☐ 3 | matin ☐ 4 | trésor ☐ 5 |
| Ligne 10 | soixante ☐ 1 | lundi ☐ 2 | rose ☐ 3 | visage ☐ 4 | six ☐ 5 |
| Ligne 11 | ciseau ☐ 1 | aout ☐ 2 | pays ☐ 3 | balai ☐ 4 | fille ☐ 5 |
| Ligne 12 | sept ☐ 1 | lourd ☐ 2 | femme ☐ 3 | garage ☐ 4 | hibou ☐ 5 |

# Exercice 17 (suite)

Si l'élève termine en moins de 60 secondes, reporter le temps exact ici :

|__|__| secondes

**Nombre de mots correctement lus en 1 minute :**

**Score de fluence* :**

*nombre de mots correctement lus en 1 minute ; pour les élèves qui auraient lu tous les mots correctement en moins d'une minute, appliquer la règle de trois suivante : (60 mots x 60 secondes) / temps mis pour lire tous les mots. Le calcul de ce score n'est pas nécessaire pour la saisie sur le portail mais permet d'indiquer cette information à l'élève.

# Exercice 18

[Démarrer le chronomètre.]

[Dans le texte ci-dessous :
- Barrer uniquement les mots incorrectement lus ou non lus ;
- Entourer le dernier mot lu si l'élève n'a pas terminé en 60 secondes.

Dans les cases :
- Écrire le nombre de mots lus par l'élève en une minute ;
- Calculer le score de fluence.

| | |
|---|---|
| Madame et Monsieur Petit vivent dans une grande maison entourée | 10 |
| d'un jardin avec leur chien, Médor. La porte du jardin reste toujours | 22 |
| fermée pour que Médor ne s'échappe pas. Médor aime se coucher | 33 |
| en regardant le ciel. Au début de l'hiver, Madame et Monsieur | 44 |
| Petit décident de le mettre dans la cuisine, bien au chaud. Comme | 56 |
| il préfère s'endormir en regardant les étoiles, Médor aboie très fort | 67 |
| et très longtemps au début de la nuit. Madame et Monsieur Petit | 79 |
| n'arrivent plus à dormir. Au bout d'une semaine, ils décident de | 90 |
| remettre Médor dans le jardin, mais avec une niche et une couverture. | 102 |

Si l'élève termine en moins de 60 secondes, reporter le temps exact ici :
|__|__| secondes

**Nombre de mots correctement lus en 1 minute :**

**Score de fluence* :**

*nombre de mots correctement lus en 1 minute ; pour les élèves qui auraient lu tous les mots correctement en moins d'une minute, appliquer la règle de trois suivante : (102 mots x 60 secondes) / temps mis pour lire tous les mots. Le calcul de ce score n'est pas nécessaire pour la saisie sur le portail mais permet d'indiquer cette information à l'élève.

# QUESTIONNAIRE

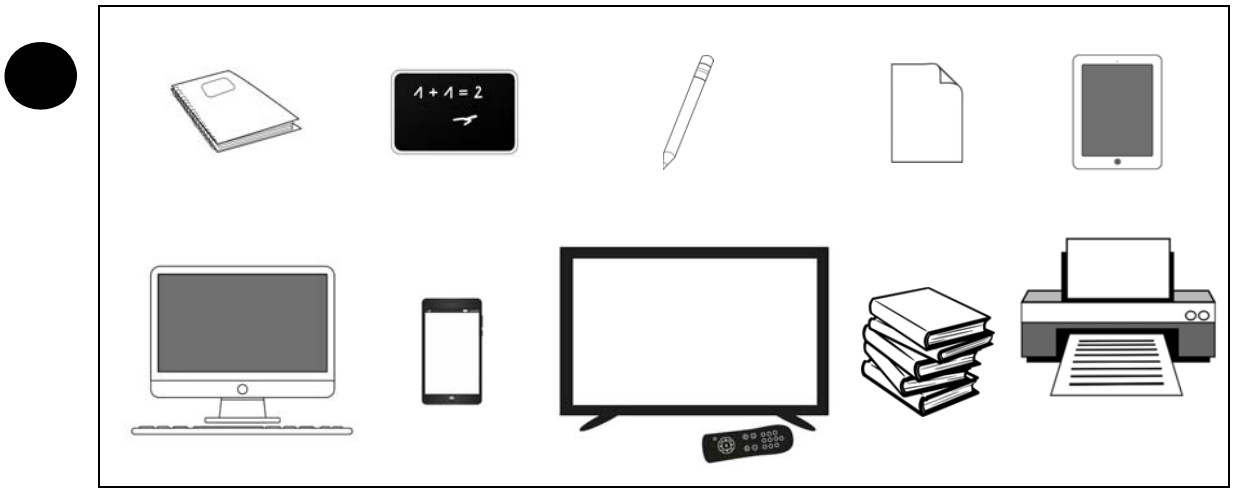


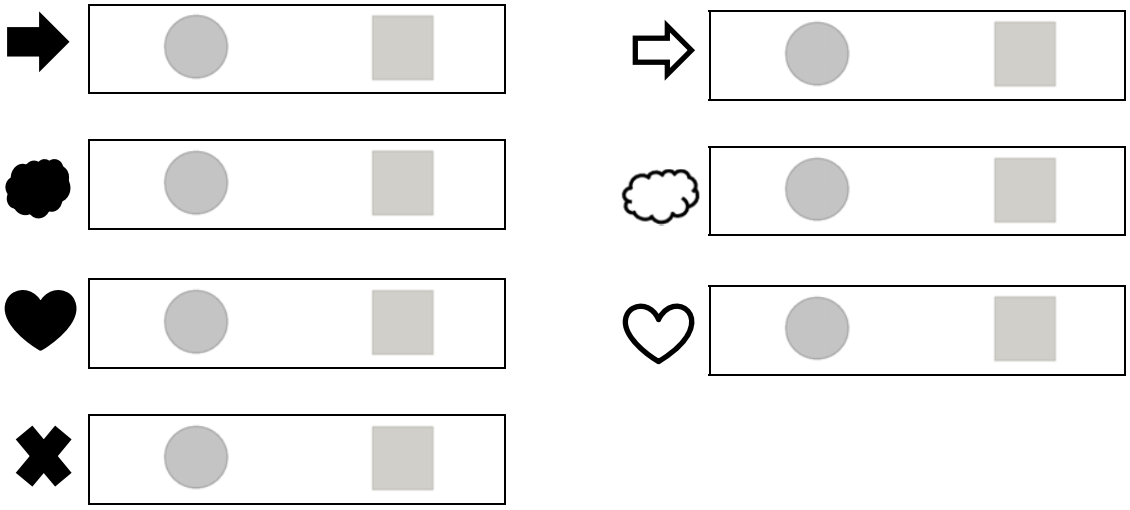

***A renseigner par l'enseignant***

Sur la période « post-confinement », est-ce que l'élève est revenu à l'école avant les vacances d'été ?

☐ Oui, tous les jours.
☐ Oui, plusieurs fois par semaine.
☐ Oui, moins souvent.
☐ Non, jamais.
☐ Sans objet (l'école n'a pas réouvert).